Comparing Sizes

P

Preschool

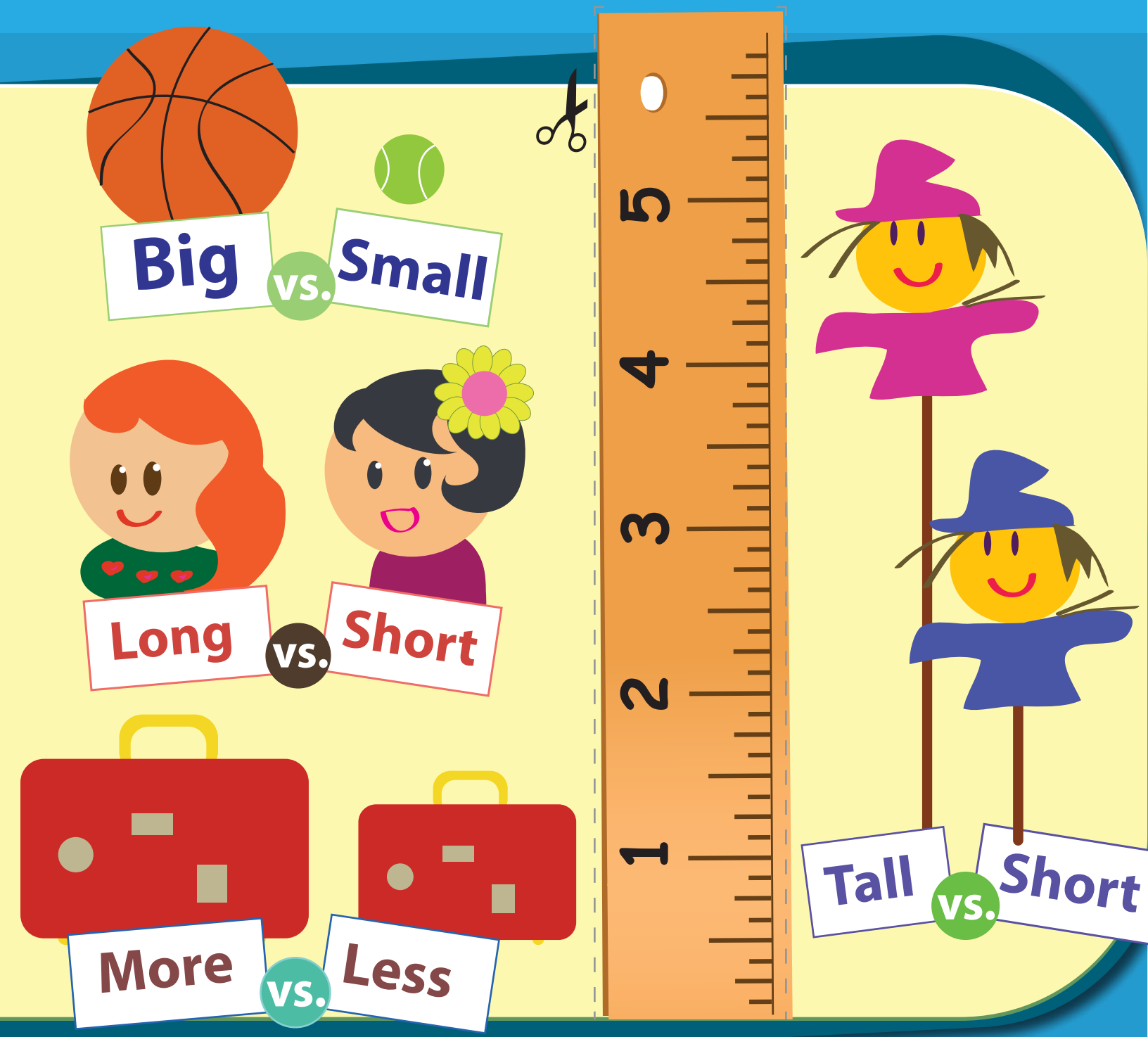

education.com

Table of Contents

Comparing Sizes

Shapes 'n Sizes
Count and Classify!
Which Snake is the Longest?
How Tall Are They? #1
How Tall Are They? #2
More or Less: School Supplies
More or Less: Toy Animals
More or Less: Party Favors
Big vs. Small
More vs. Less
Long vs. Short
Short vs. Tall
Which One is Bigger?
Which Animal is Heavier?

Certificate of Completion

Want more workbooks? Join Education.com Plus to save time and money.
http://www.education.com/education-plus/

Copyright © 2012 Education.com. All Rights Reserved

Shapes 'n' Sizes I

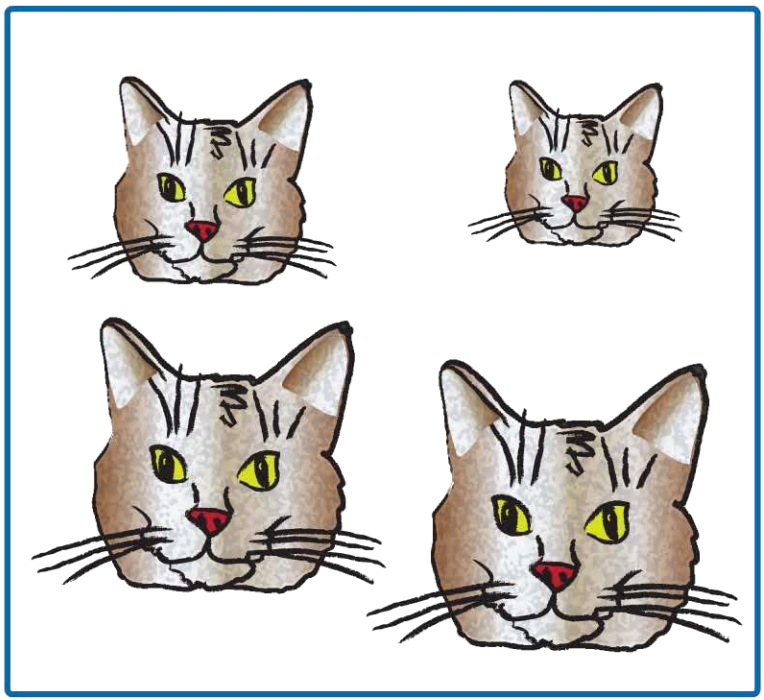

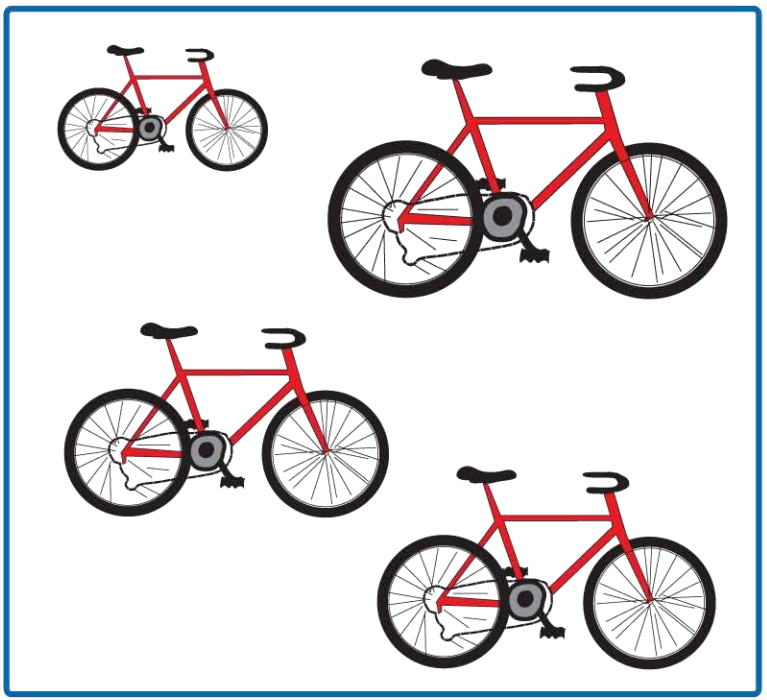

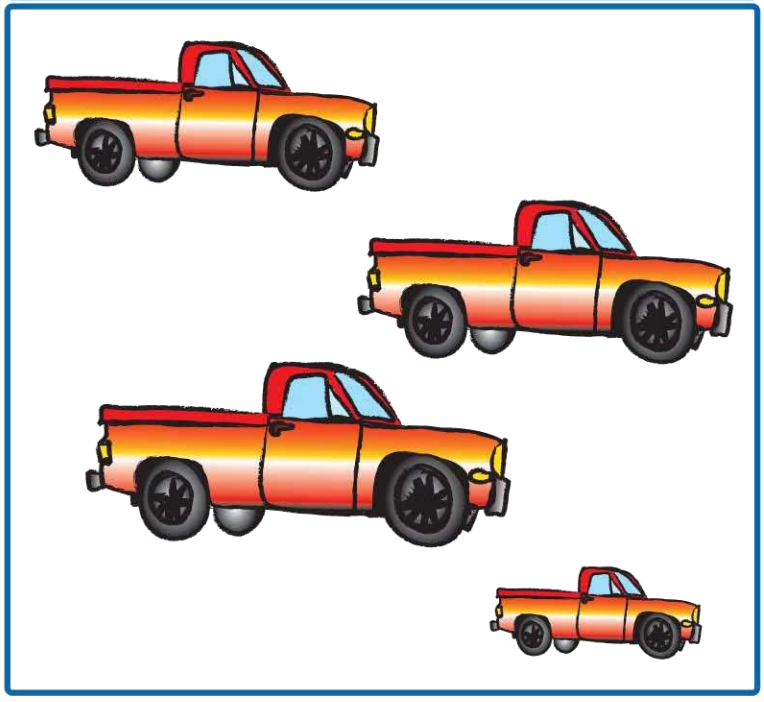

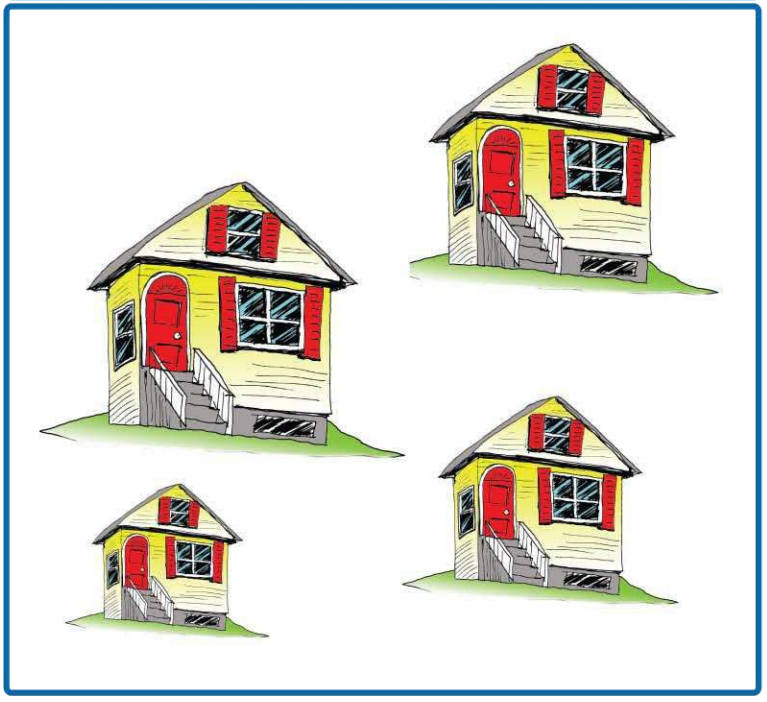

Draw a circle around the biggest object in each group.

Now make your own challenge. Draw your own groups of big and small objects on the back or on a separate sheet of paper.

education.com Copyright 2009-2010 Education.com

Count and Classify!

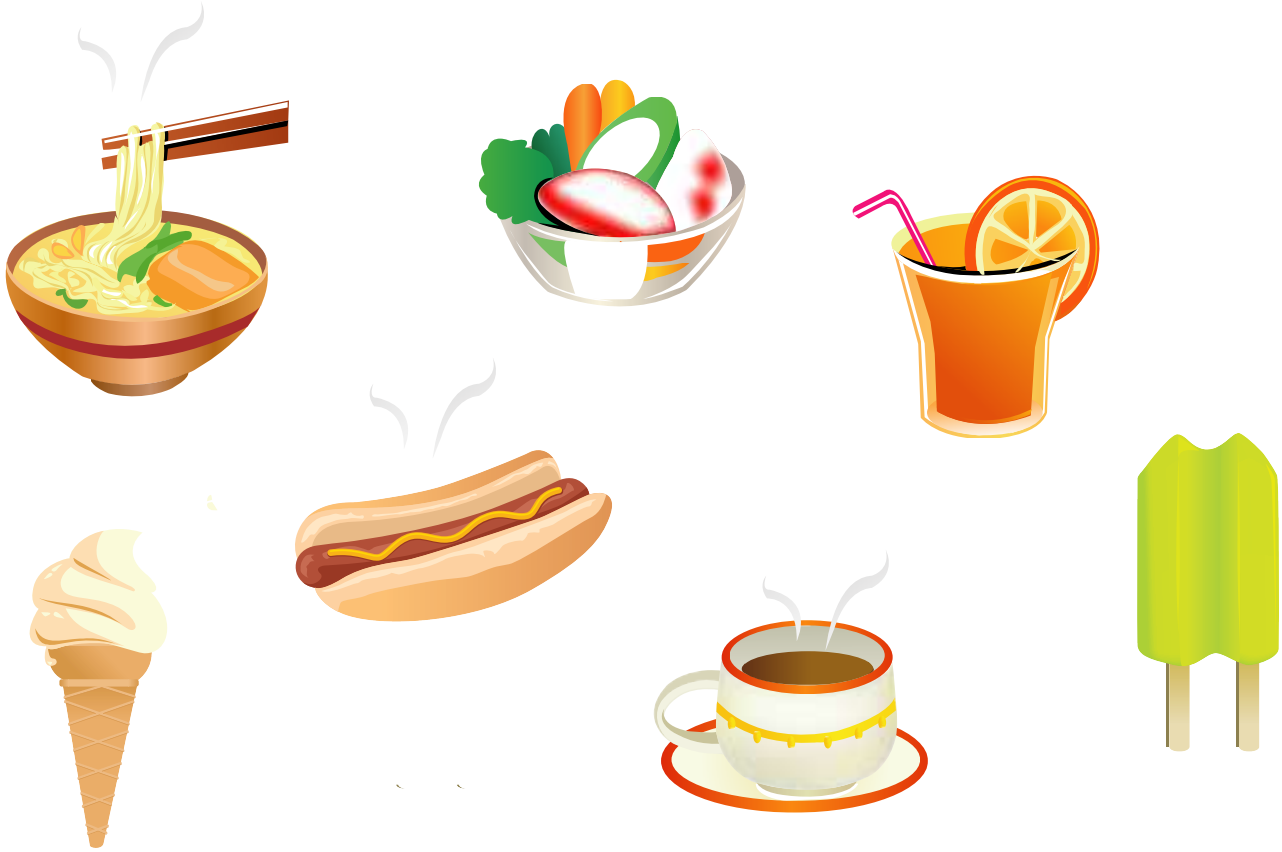

Look at the food and drinks and answer the questions below.

How Many?

Are cold? _____

Are warm? _____

Are sweet? _____

Are not sweet? _____

Are drinks? _____

Are food? _____

education.com Copyright © 2011-2012 by Education.com

Which snake is the longest?

A.

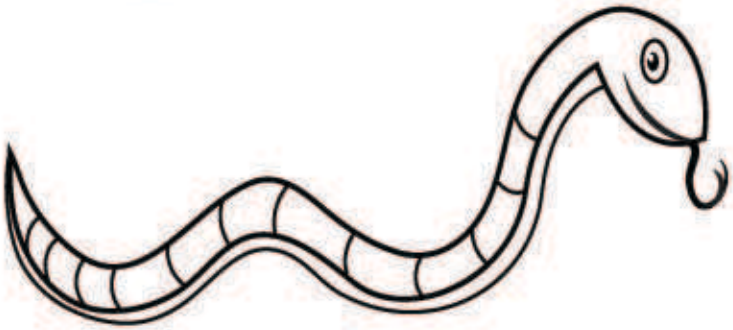

B.

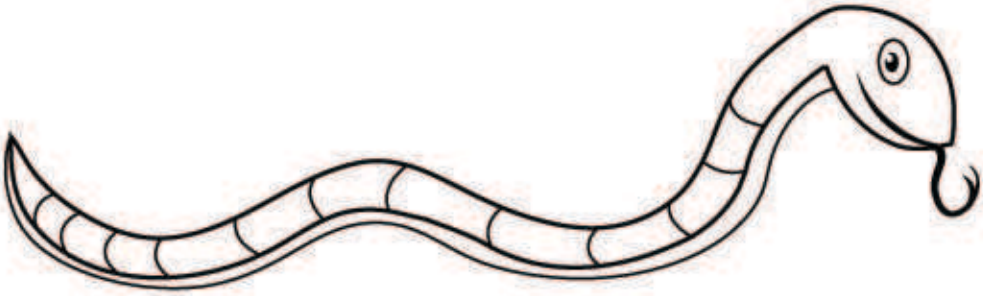

C.

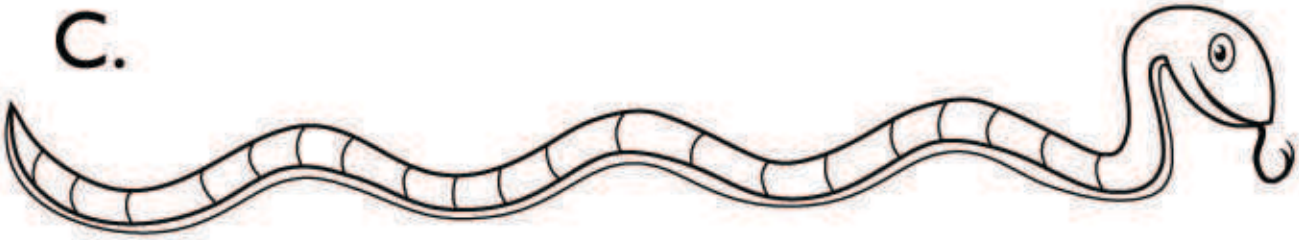

education.com Copyright © 2011-2012 by Education.com More worksheets at www.education.com/worksheets

How Tall Are They?

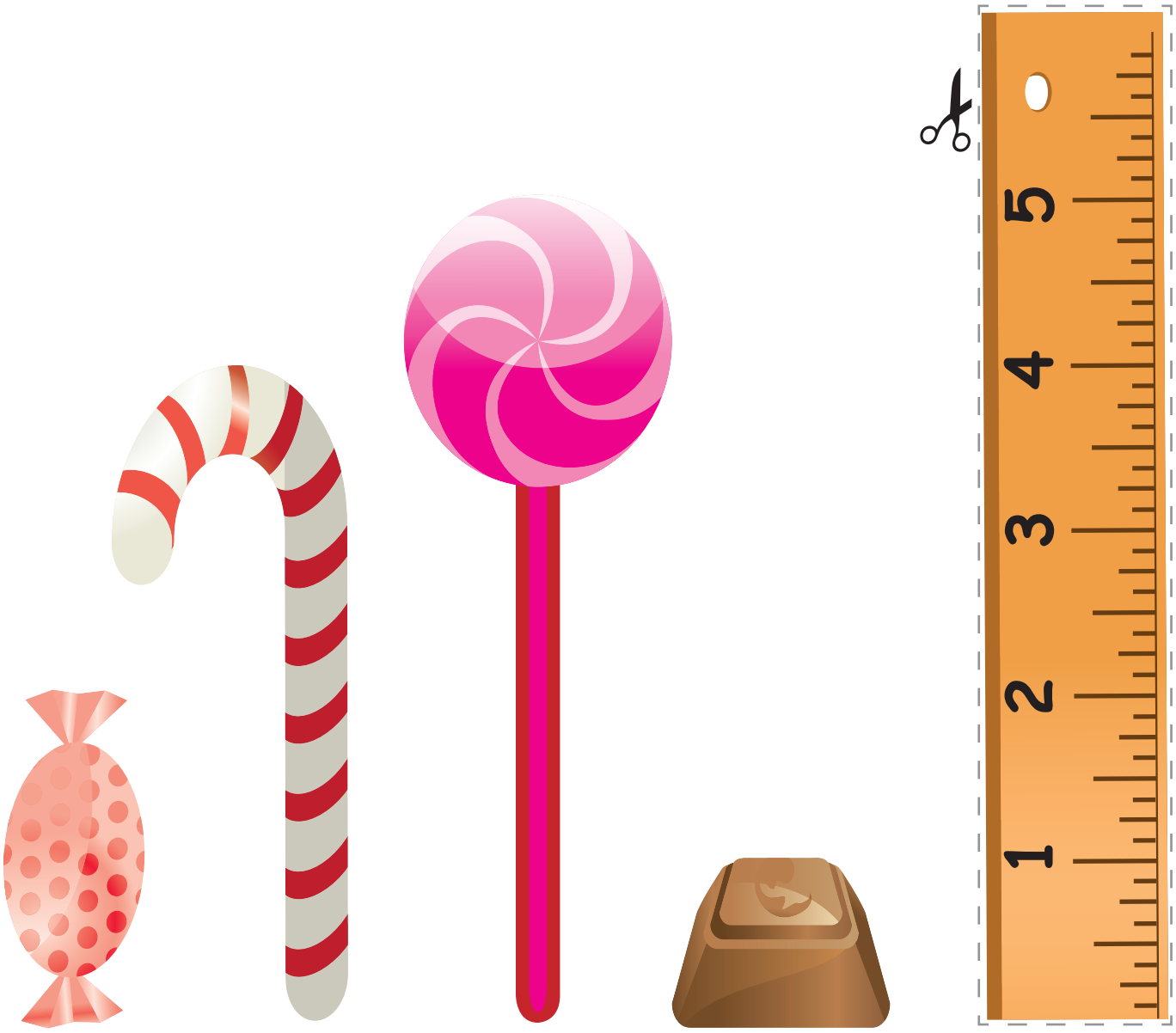

Cut out the ruler, measure each piece of candy, then write how many inches tall it is.

education.com Copyright © 2010-2011 by Education.com

How Tall Are They?

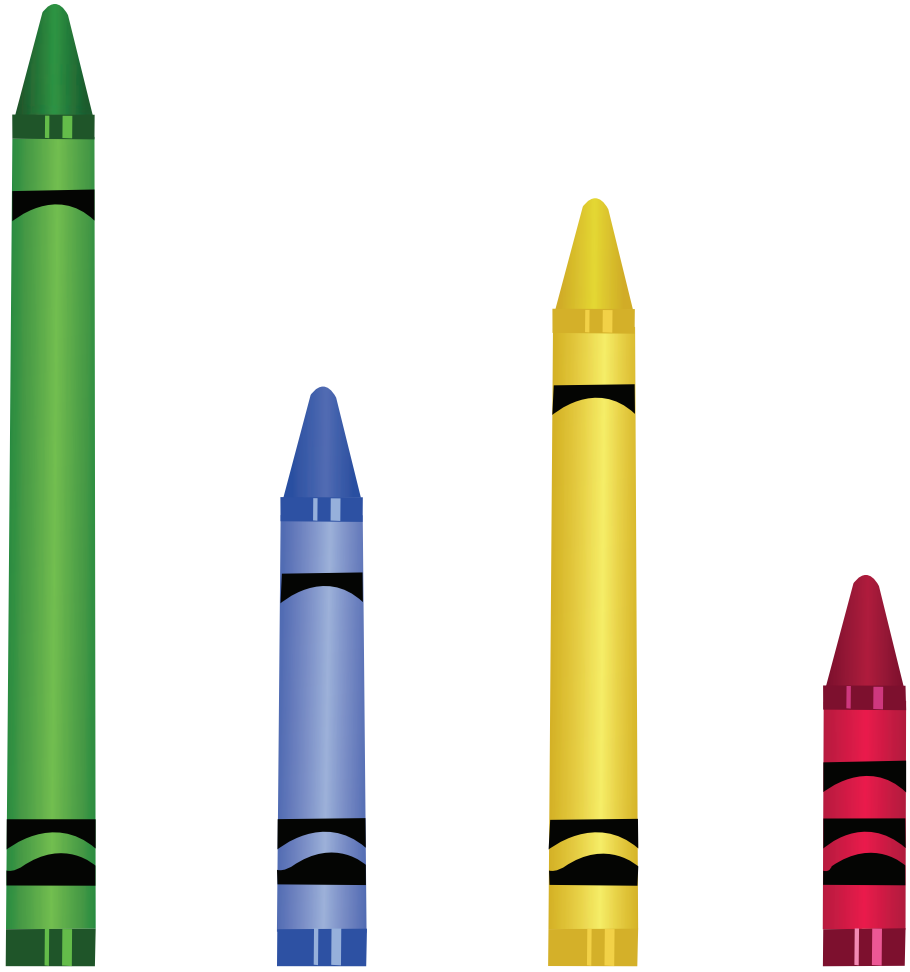

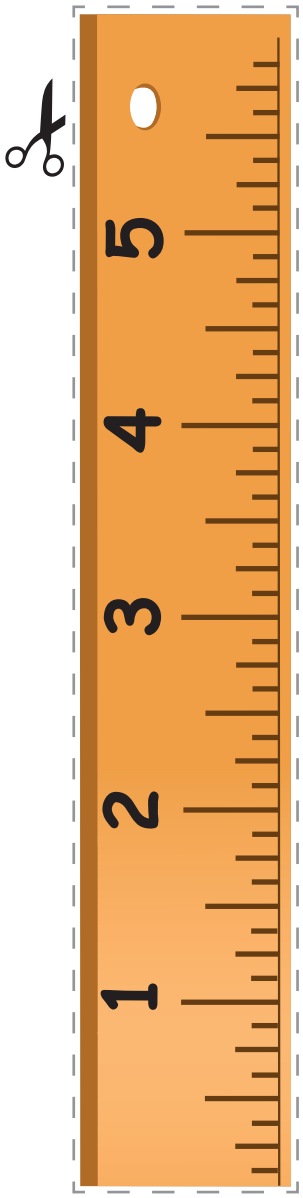

Cut out the ruler, measure each crayon, then write how many inches tall it is.

5

education.com Copyright © 2010-2011 by Education.com

More or Less?

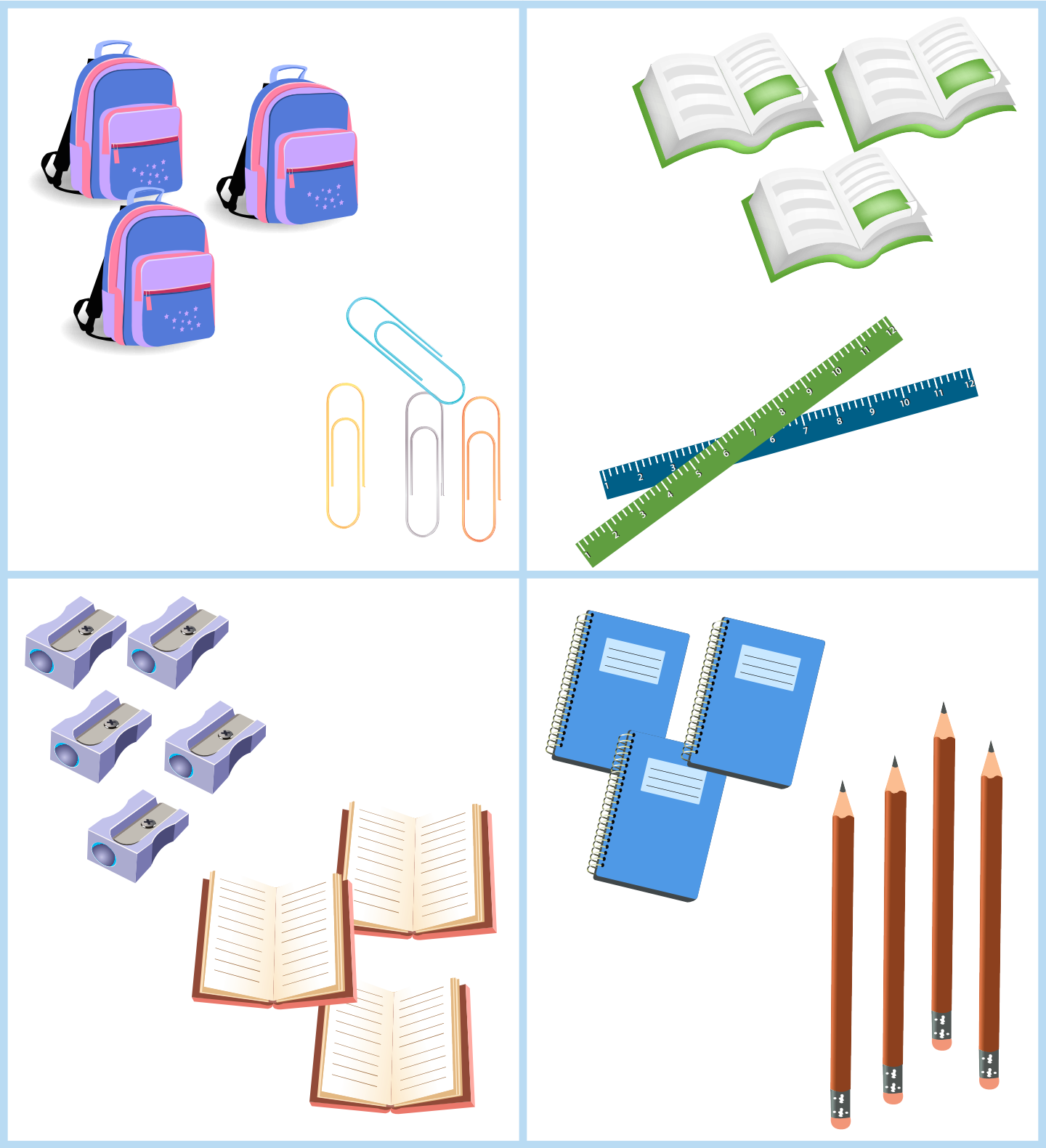

Look at the school supplies in each box,
and circle the group that has more.

education.com Copyright © 2011-2012 by Education.com

More or Less?

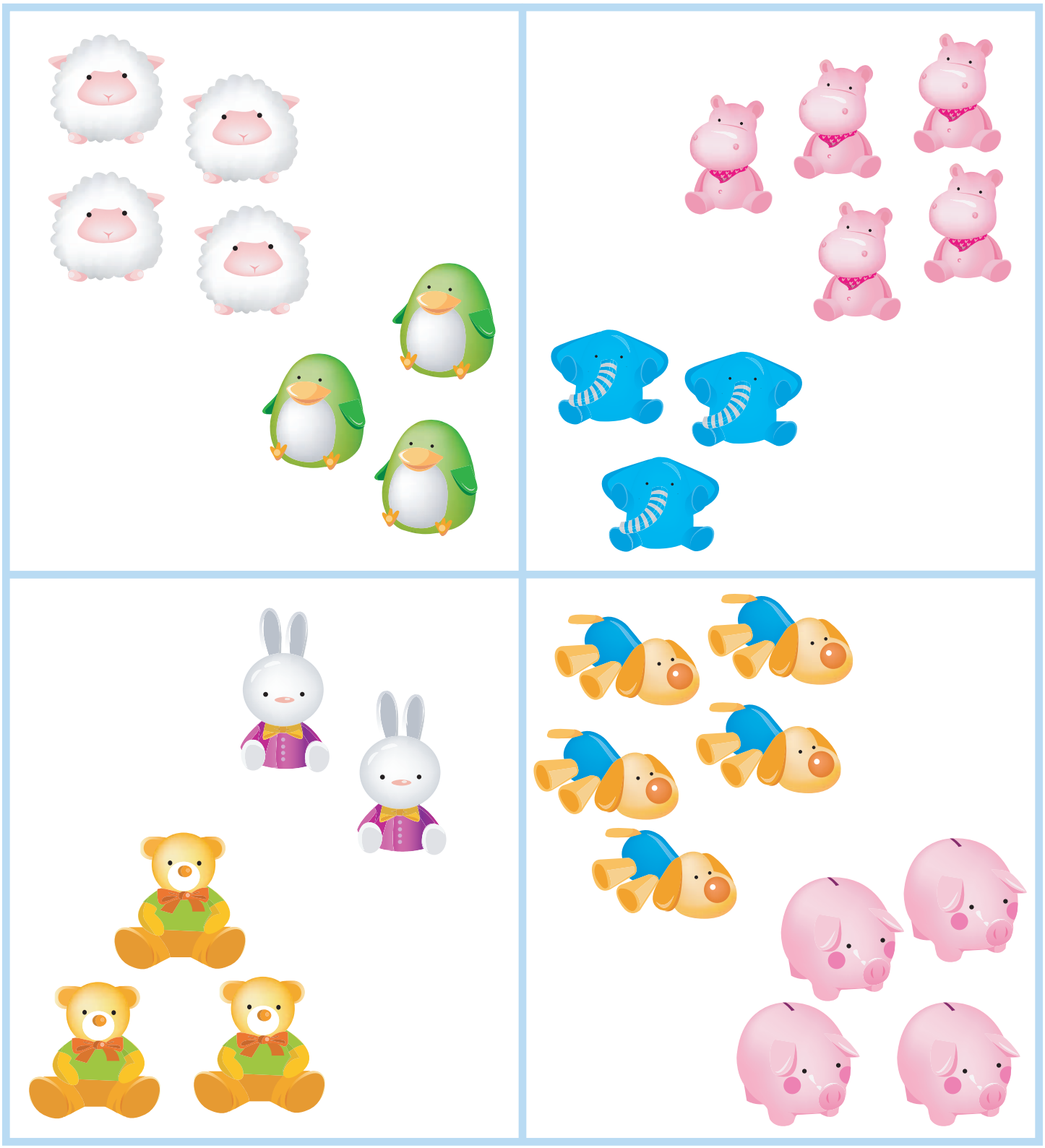

Look at the toy animals in each box,
and circle the group that has more.

education.com Copyright © 2011-2012 by Education.com

More or Less?

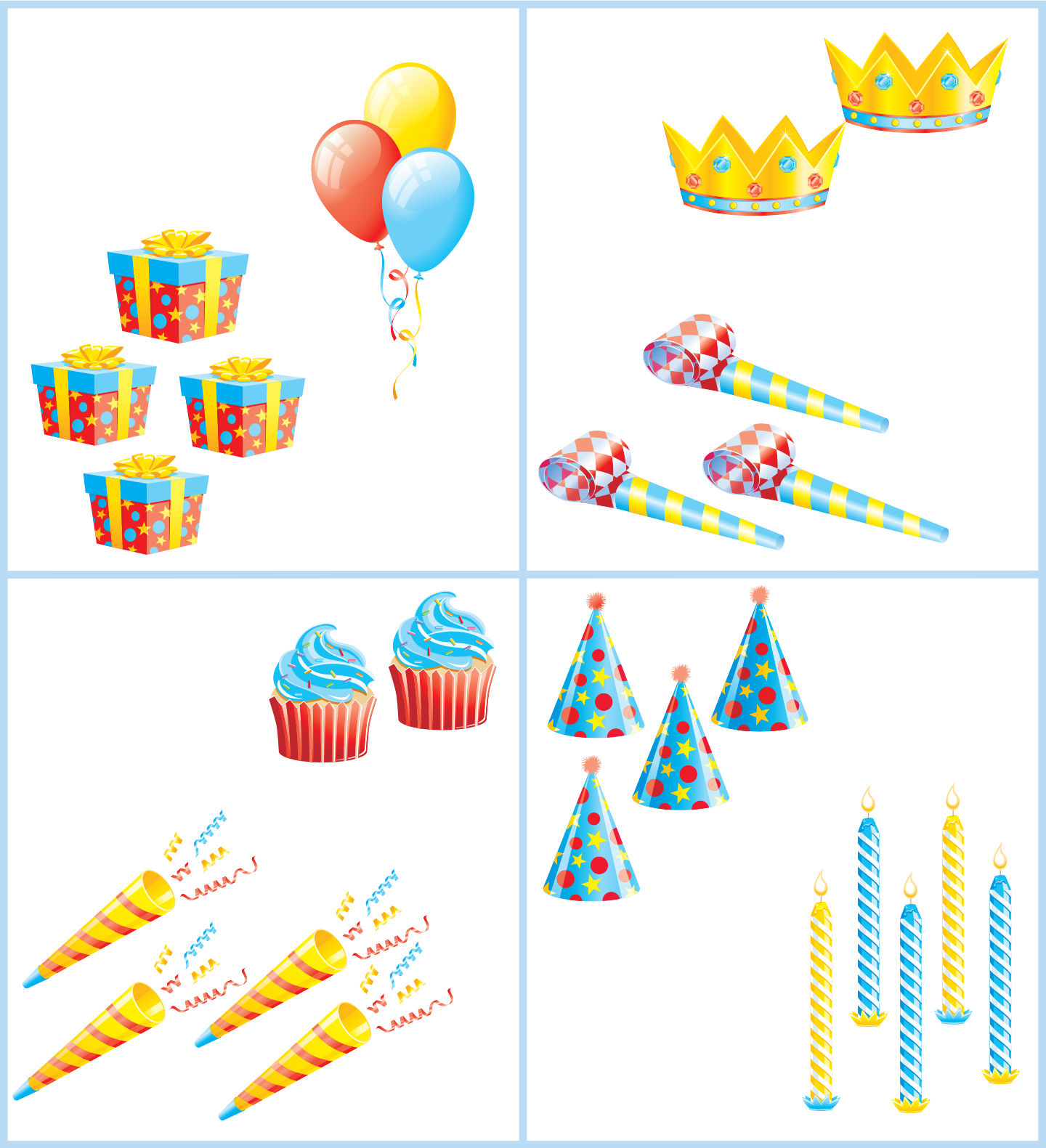

Look at the birthday party things in each box,
and circle the group that has more.

education.com Copyright © 2011-2012 by Education.com

Preschool

Comparison: Size

Big vs. Small

Look at the pictures below and answer the questions by circling the correct picture.

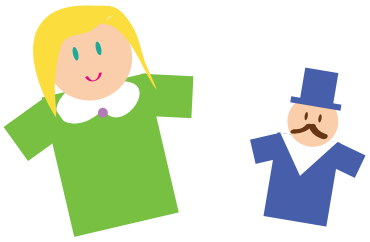

Which is ***bigger***?

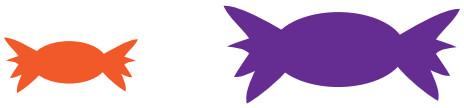

Which is ***smaller***?

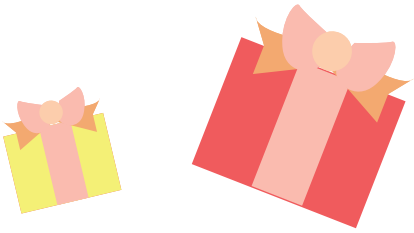

Which is ***smaller***?

Which is ***bigger***?

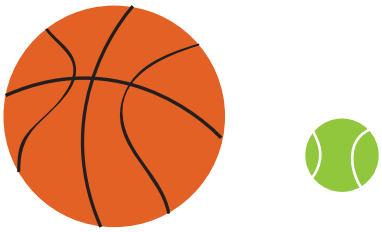

Draw a ***smaller*** ice cream.

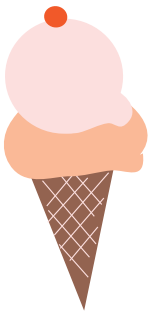

Draw a ***bigger*** fish.

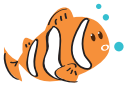

education.com Copyright © 2010-2011 by Education.com

Preschool

Comparison: Quantity

More vs. Less

Look at the pictures below and answer the questions by circling the correct picture.

Which can hold ***more***?

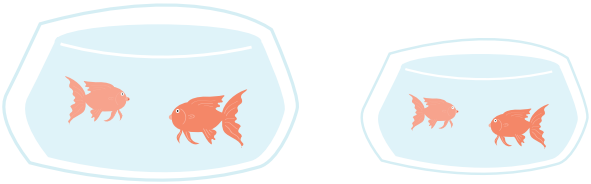

Which can hold ***less***?

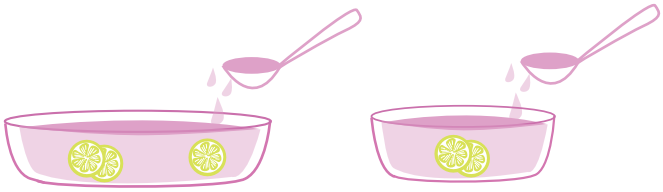

Which can carry ***less***?

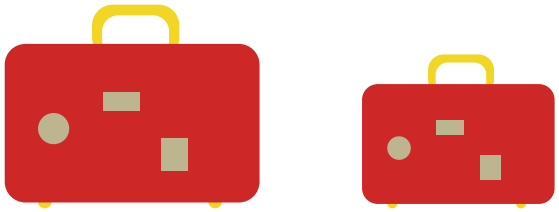

Which can carry ***more***?

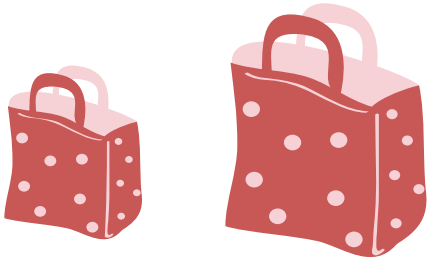

Draw a ***box that can hold more.***

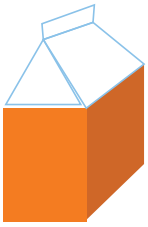

Draw a ***bucket that can hold more.***

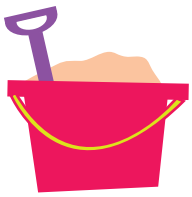

education.com Copyright © 2010-2011 by Education.com

Preschool

Comparison: Size

Long vs. Short

Look at the pictures below and answer the questions by circling the correct picture.

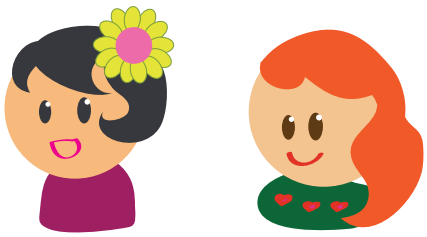

Whose hair is ***shorter***?

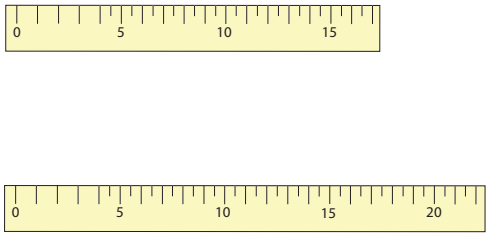

Which ruler is ***longer***?

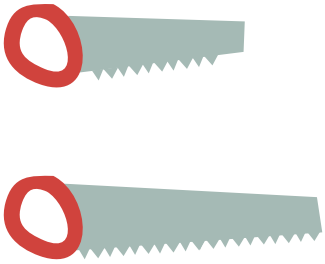

Which saw is ***longer***?

Which necktie is ***shorter***?

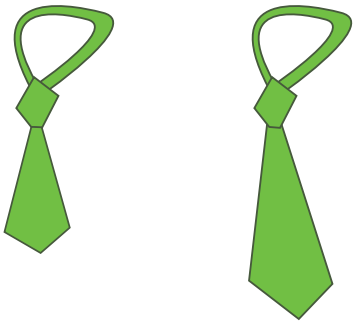

Draw a ***longer*** sword.

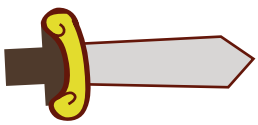

Draw a ***longer*** toothbrush.

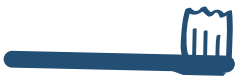

education.com Copyright © 2010-2011 by Education.com

Preschool

Comparison: Size

Short vs. Tall

Look at the pictures below and answer the questions by circling the correct picture.

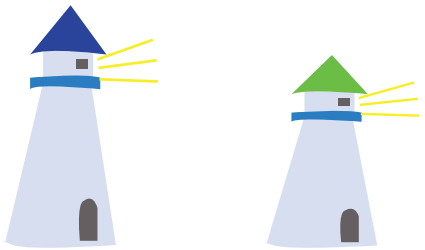

Which lighthouse is ***taller***?

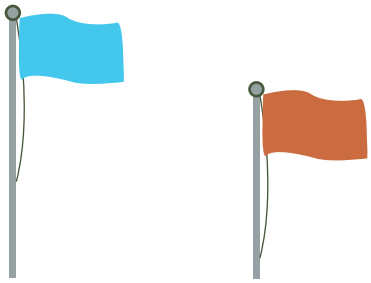

Which flag is ***shorter***?

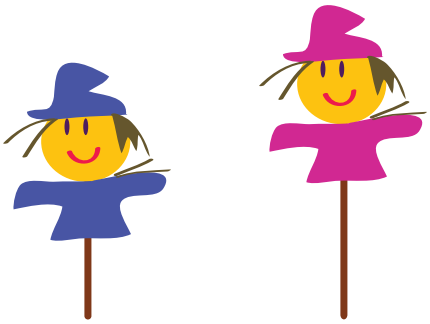

Which scarecrow is ***shorter***?

Which glass is ***taller***?

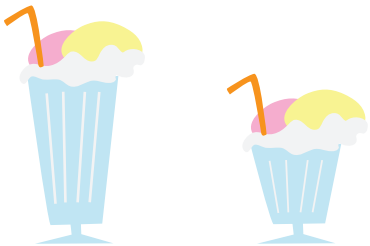

Draw a ***shorter*** snowman.

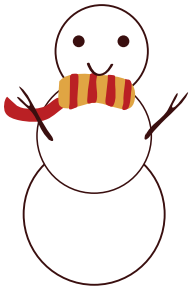

Draw a ***taller*** box.

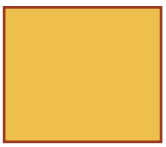

education.com Copyright © 2010-2011 by Education.com

Which one is bigger?

CIRCLE the biggest...

Apple

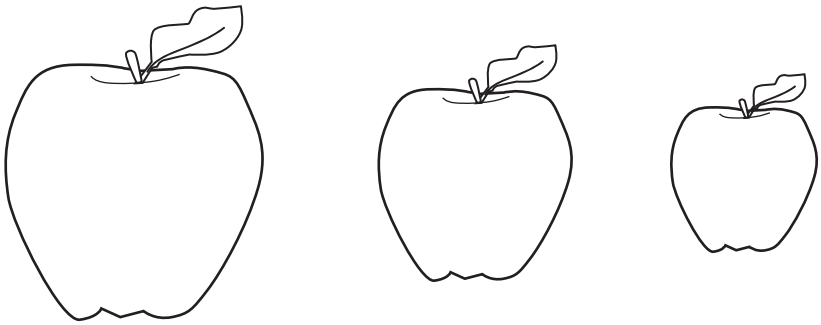

Carrot

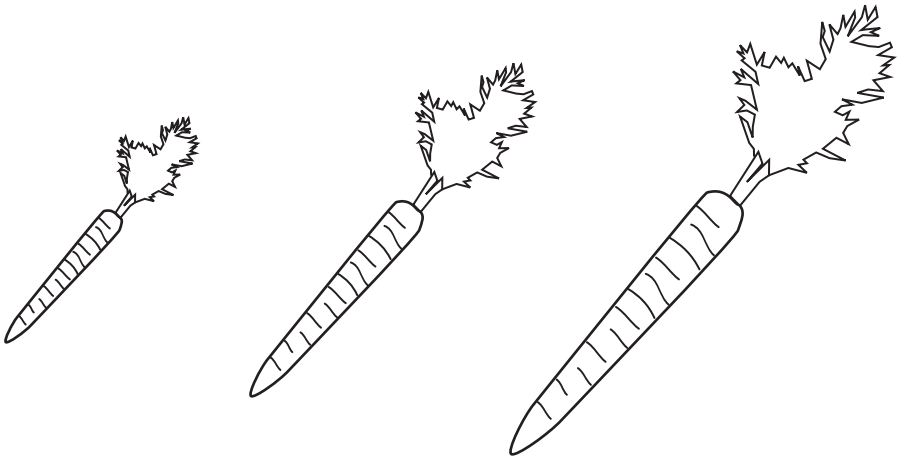

Cheese

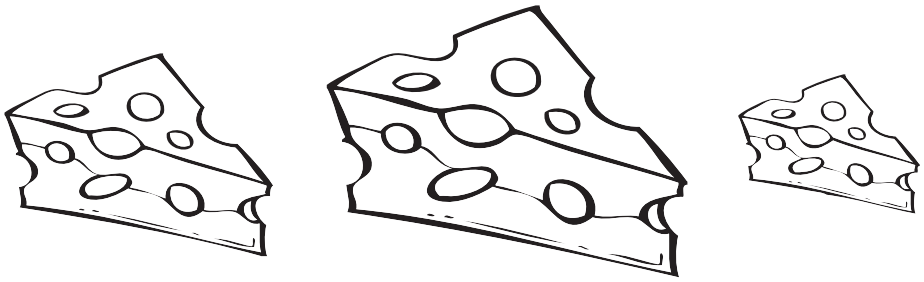

Copyright 2010-2011 Education.com

Which animal is heavier?

If you were to weigh each of these animals, which one would weigh more?

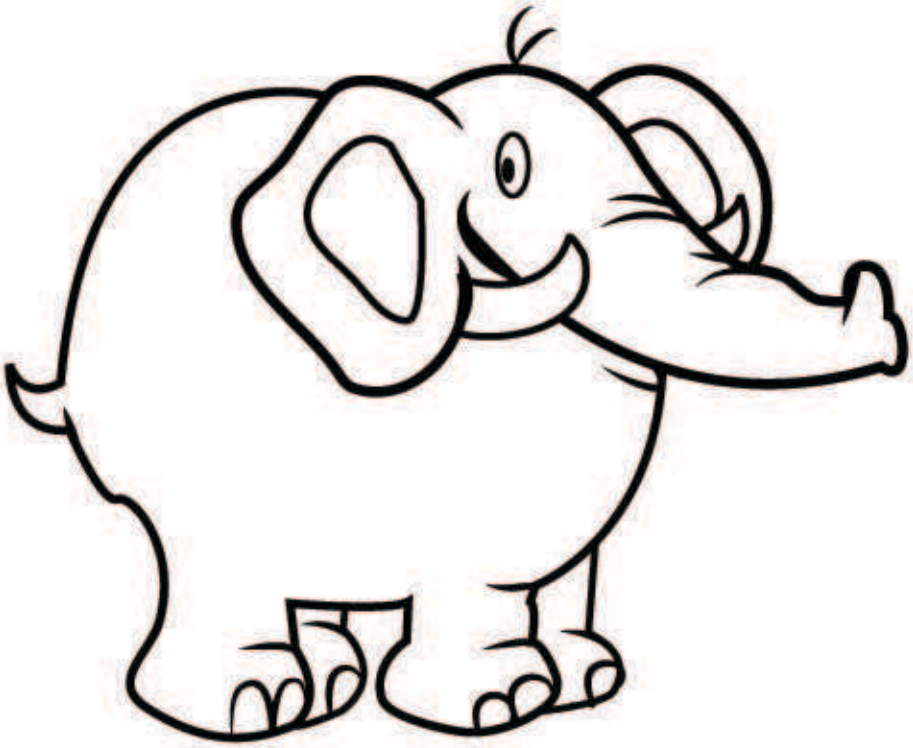

ELEPHANT

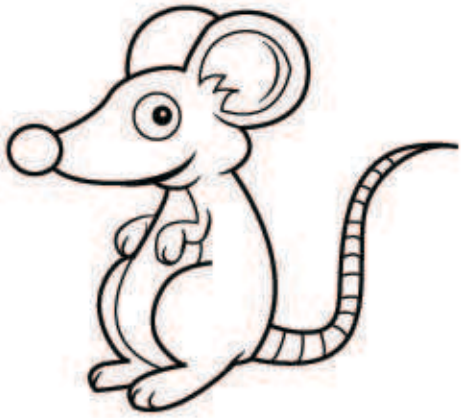

MOUSE

education.com

Copyright © 2011-2012 by Education.com

More worksheets at www.education.com/worksheets

Great job!

_____

is an Education.com math superstar

education.com