Add it Up

P
Preschool

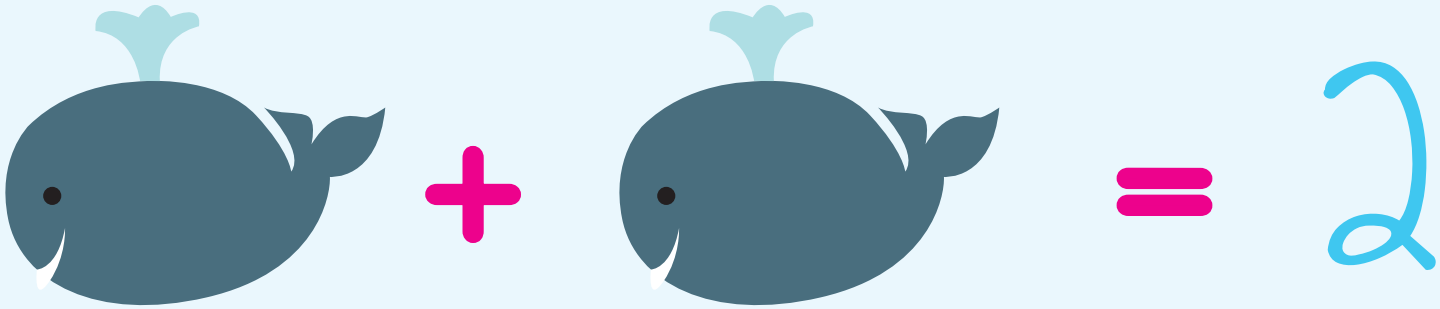

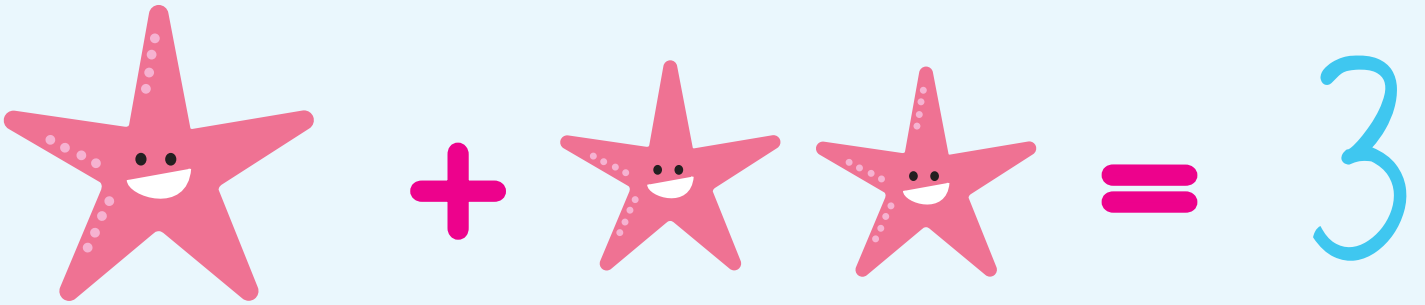

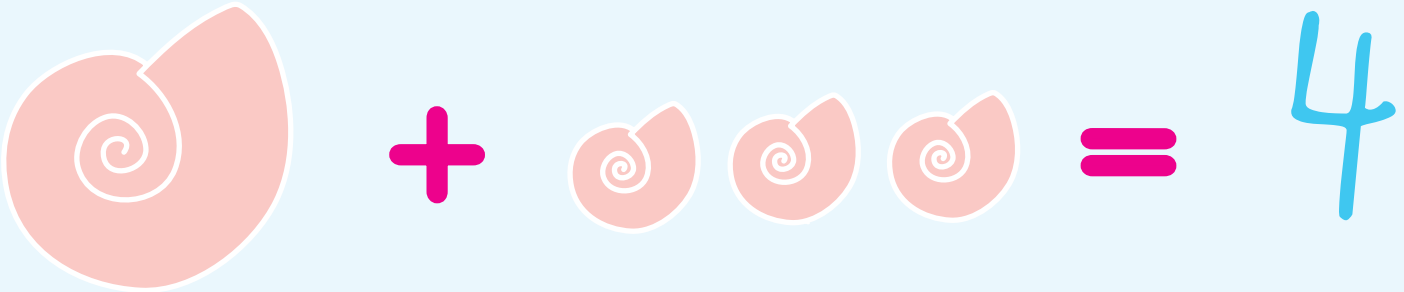

education.com

Table of Contents

Add It Up

How Many Are There? #1
How Many Are There? #2
How Many Are There? #3
How Many Are There? #4
How Many Are There? #5
Ocean Math
Veggies Addition #1
Fruity Addition #1
Veggie Math
Fruity Addition #2
Animals Addition
Garden Math
It's Spring! Addition
Harvest Time Addition
Space Math
Blossoms Addition
Twinkle, Twinkle Addition
Ducky in the Pond
It's Summer! Addition
Veggies Addition #2
Fruit Math
Flowers in the Garden

Certificate of Completion

Want more workbooks? Join Education.com Plus to save time and money.
http://www.education.com/education-plus/

Copyright © 2012 Education.com. All Rights Reserved

How Many Are There?

Add together the little birds
and write down how many there are!

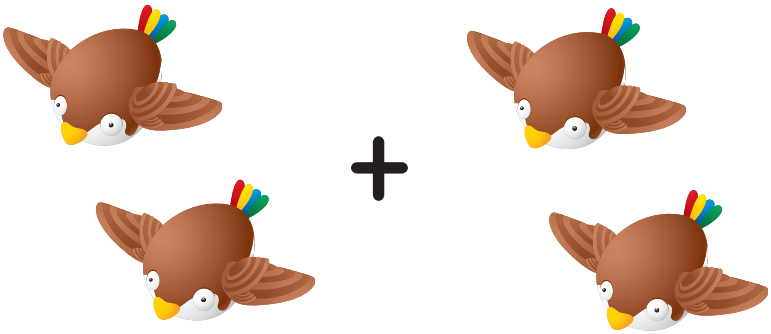

+ = 4

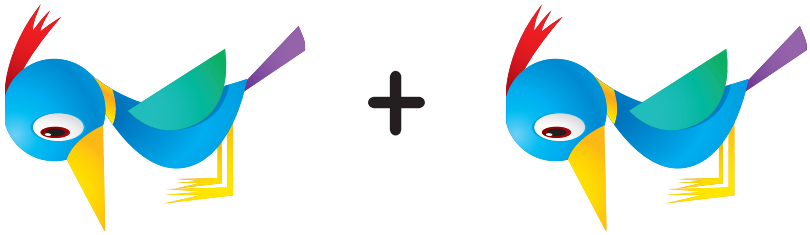

+ = _____

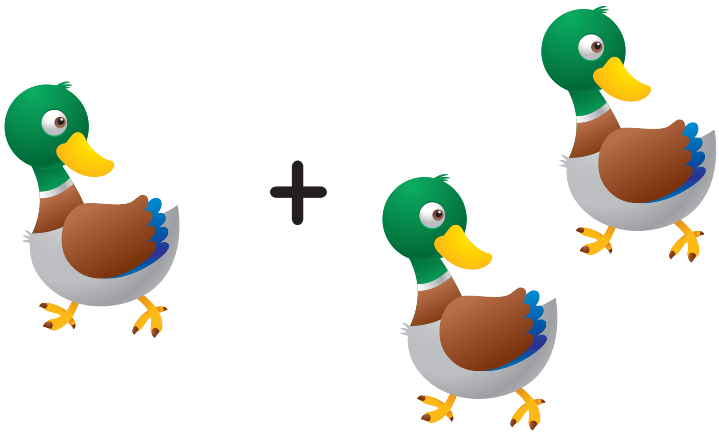

+ = _____

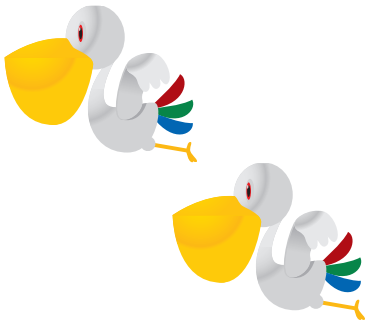

+ = _____

education.com Copyright © 2010-2011 by Education.com

How Many Are There?

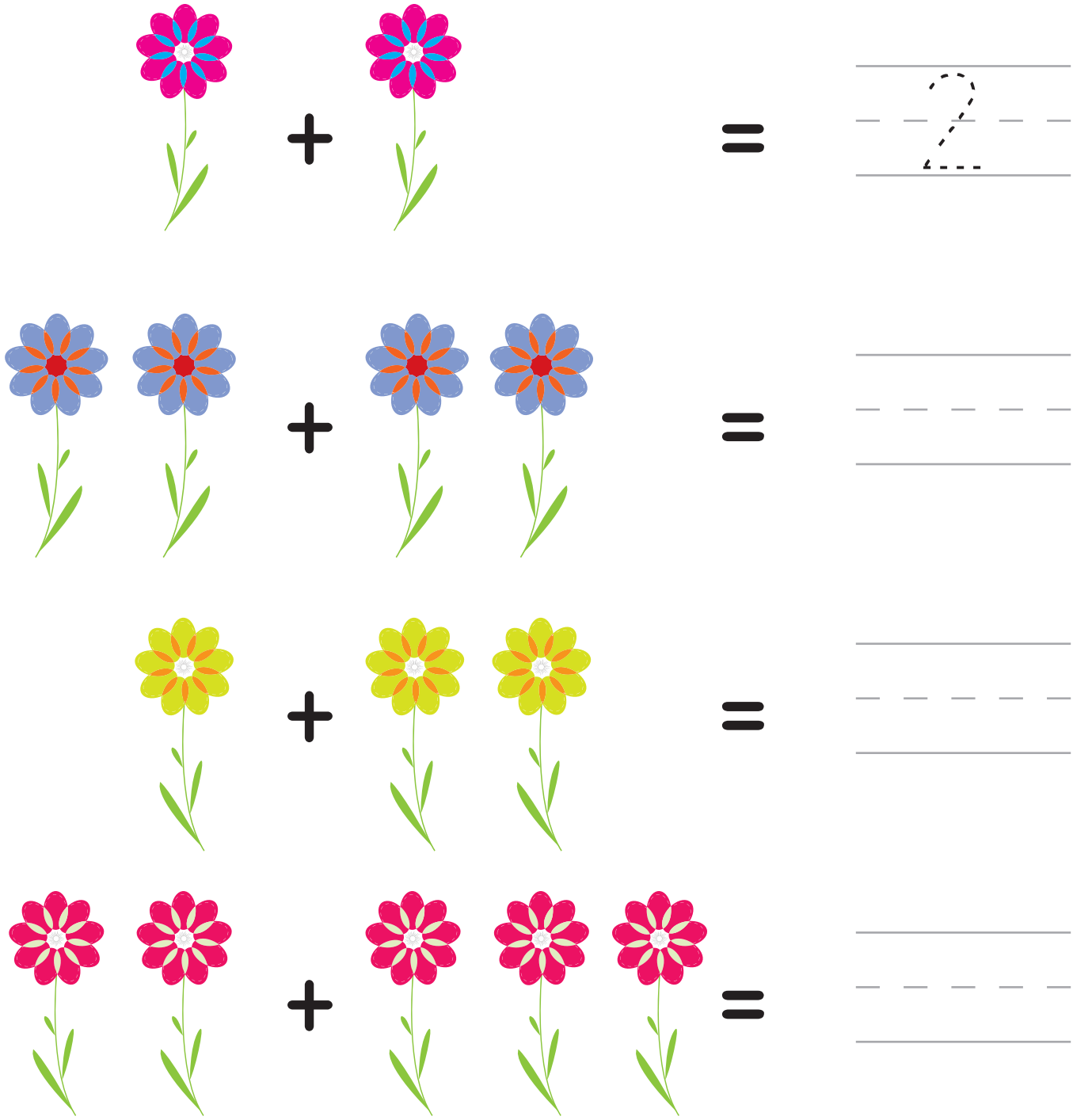

Add together the pretty flowers
and write down how many there are!

education.com Copyright © 2010-2011 by Education.com

How Many Are There?

Add together the trees
and write down how many there are!

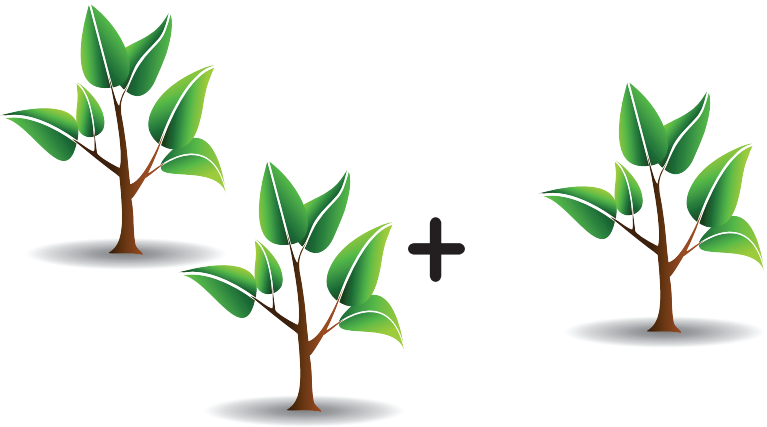

+ = 3

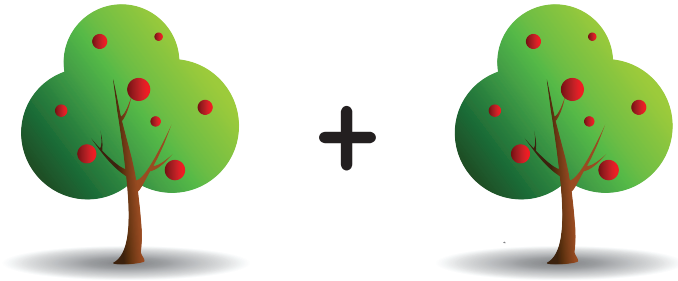

+ =

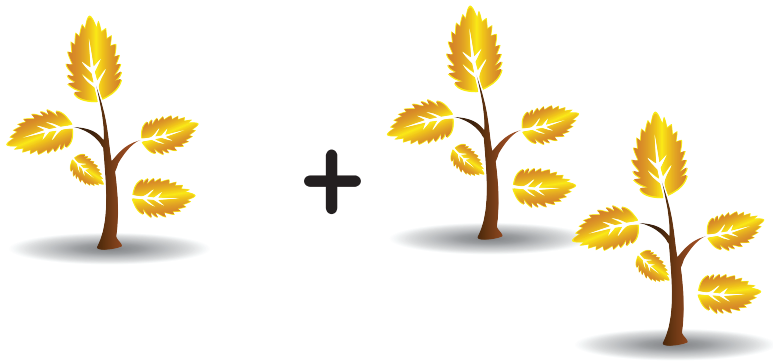

+ =

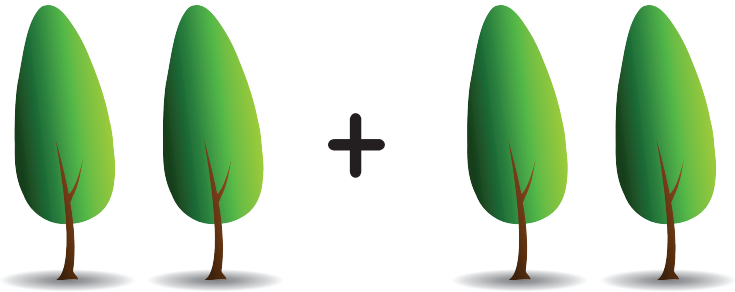

+ =

education.com Copyright © 2010-2011 by Education.com

How Many Are There?

Add together the fall leaves
and write down how many there are!

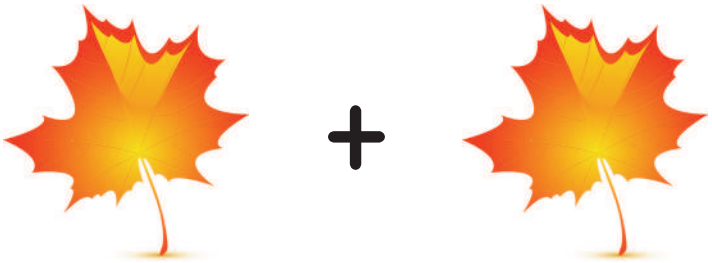

+ = 2

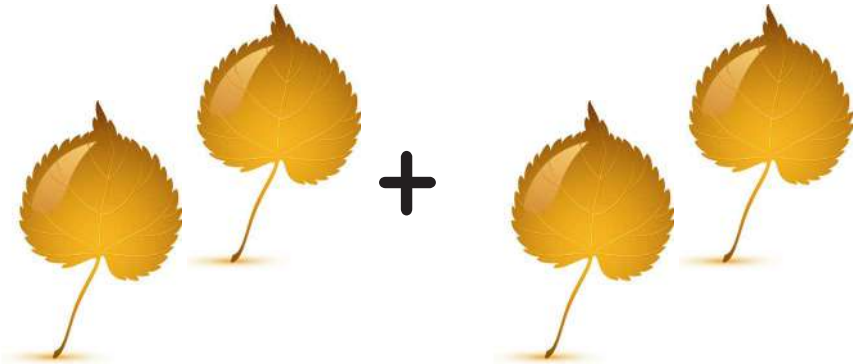

+ = _____

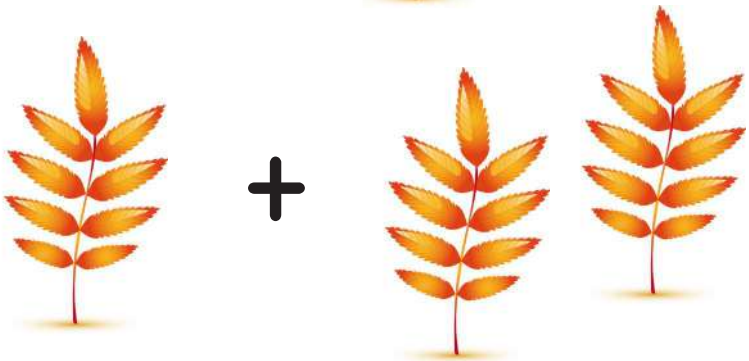

+ = _____

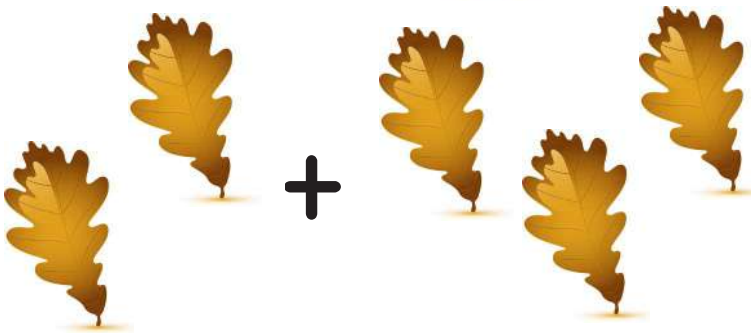

+ = _____

education.com Copyright © 2010-2011 by Education.com

How Many Are There?

Add together the swimming animals
and write down how many there are!

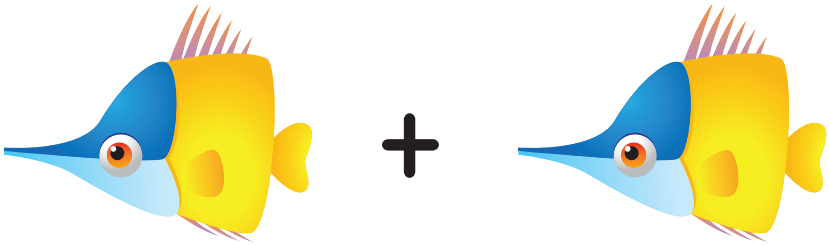

+ = 2

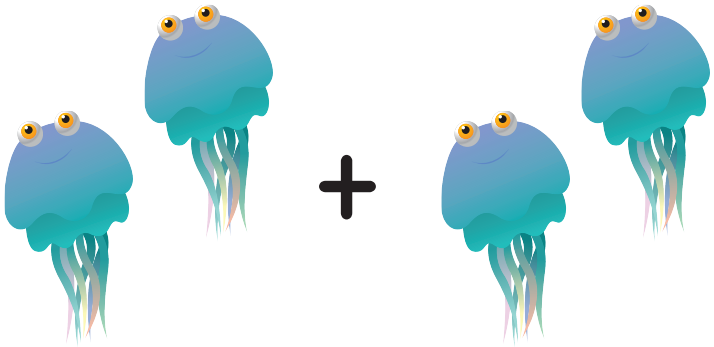

+ = _____

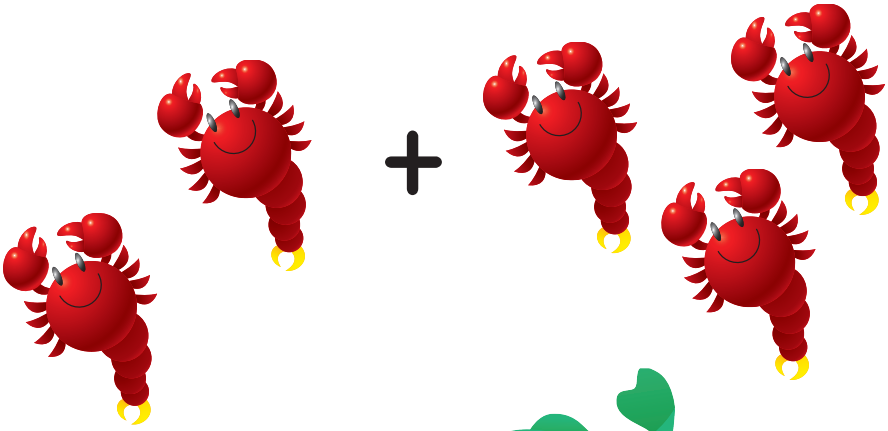

+ = _____

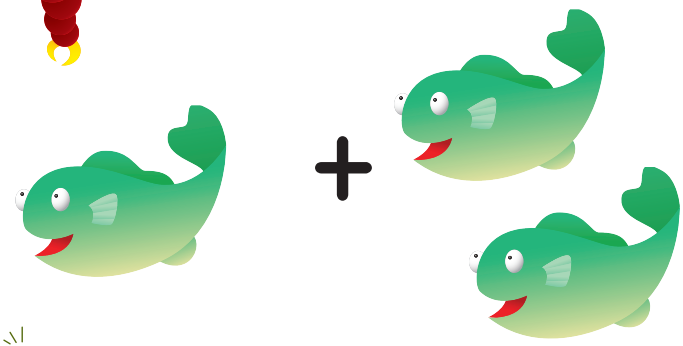

+ = _____

education.com Copyright © 2010-2011 by Education.com

easy

Ocean Math

How many of each picture do you see? Add them up and write the number in the box!

3 + 2 = ☐

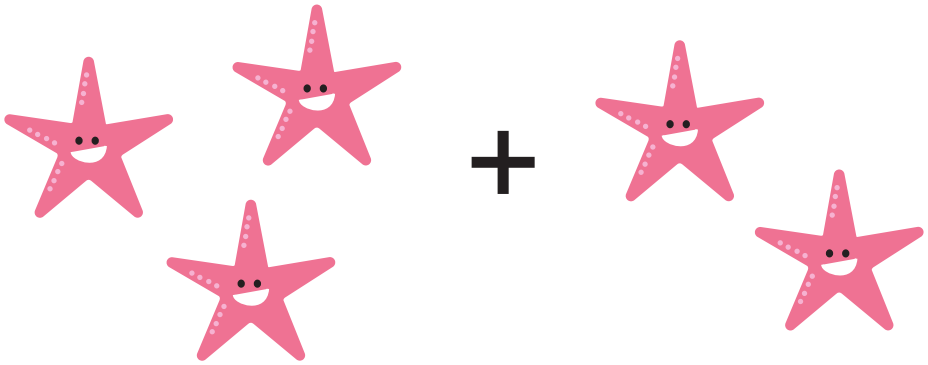

1 + 3 = ☐

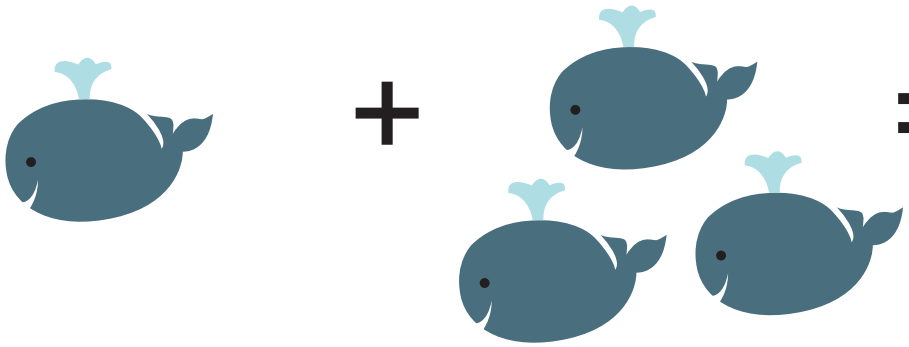

3 + 3 = ☐

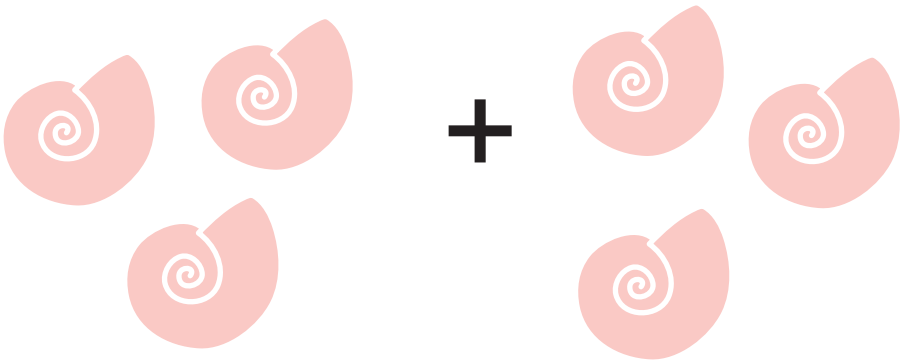

Copyright 2008-2009 Education.com

Created by : education.com
www.education.com/worksheets

Veggies
Addition

Add together the vegetables that are in each box and write your answer in the box on the right.

1

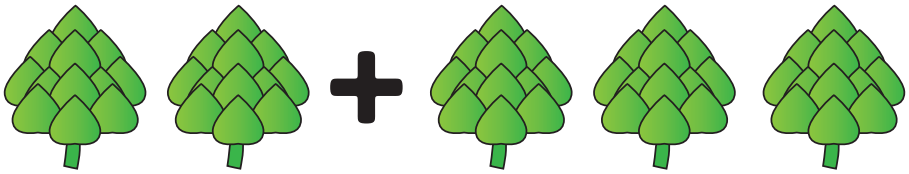

2 + 3 = _____

2

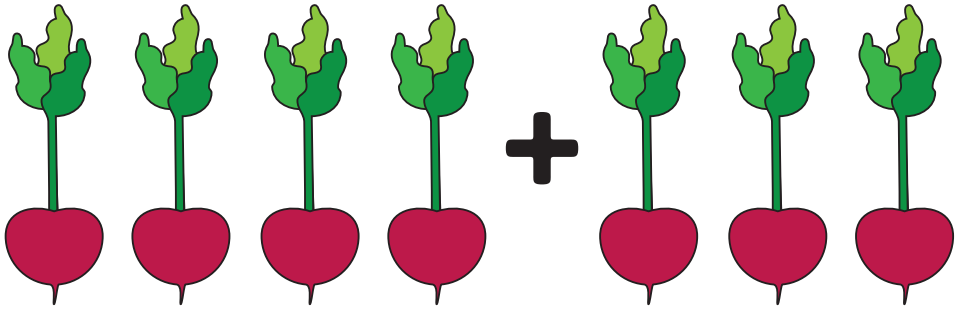

4 + 3 = _____

3

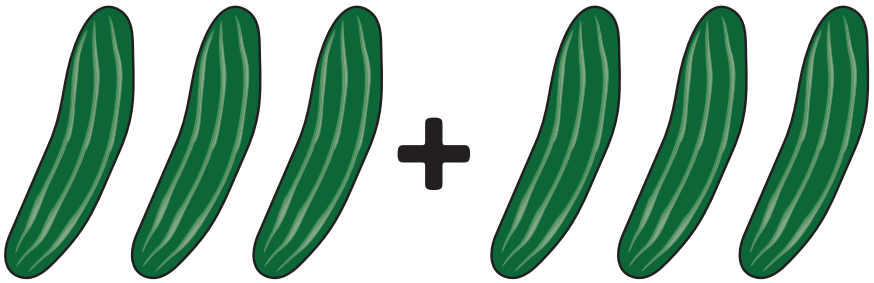

3 + 3 = _____

4

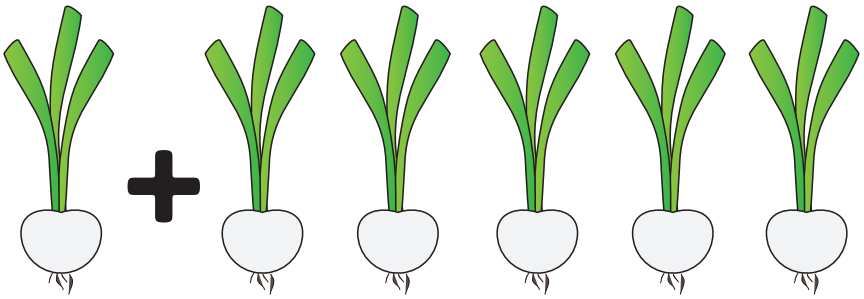

1 + 5 = _____

education.com Copyright © 2011-2012 by Education.com

Fruity Addition

Add together the fruits that are in each box and write your answer in the box on the right.

1

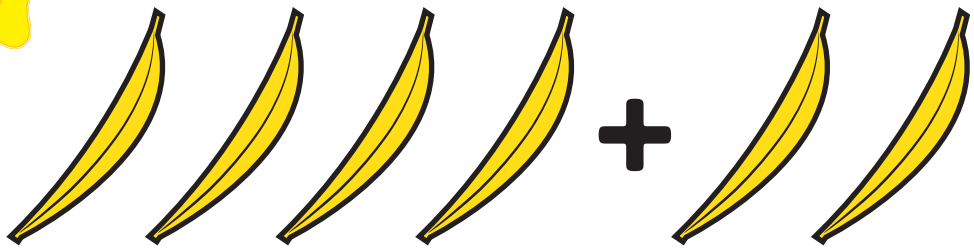

4
+2
_____

2

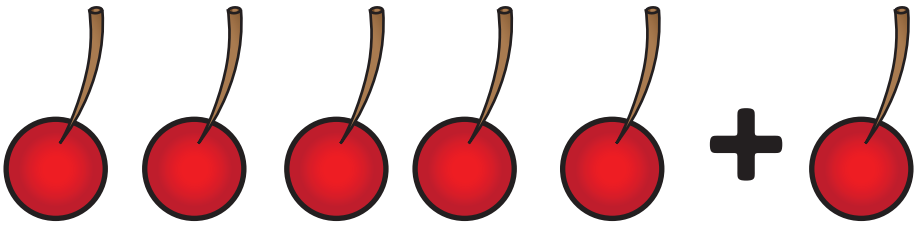

5
+1
_____

3

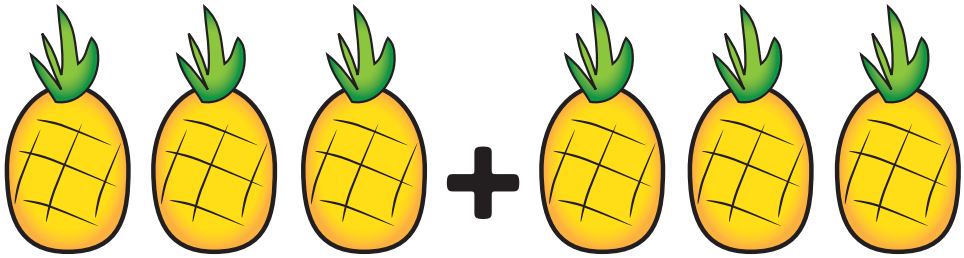

3
+3
_____

4

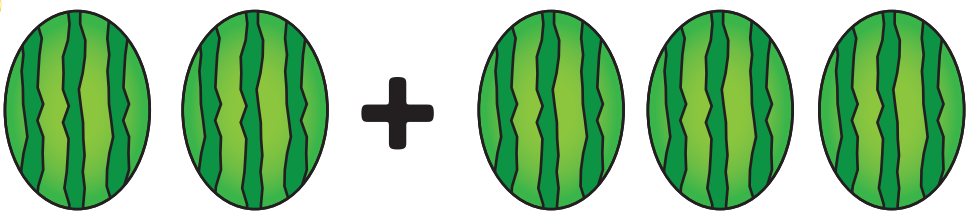

2
+3
_____

education.com Copyright © 2011-2012 by Education.com

medium

Veggie Math

How many of each picture do you see? Add them up and write the number in the box!

3

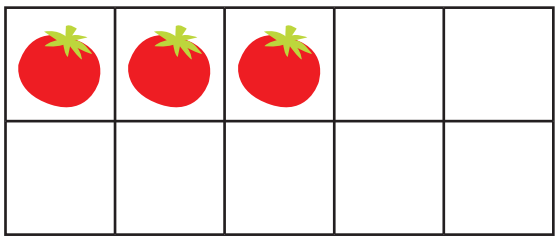

+

10

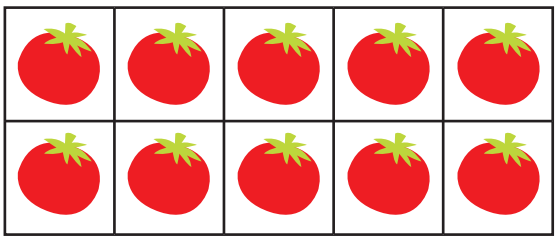

= ☐

7

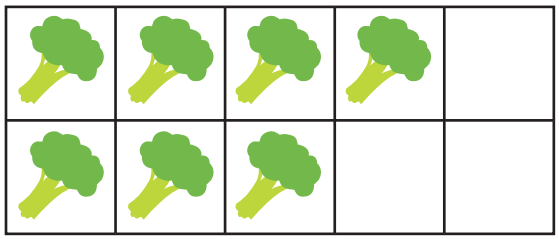

+

7

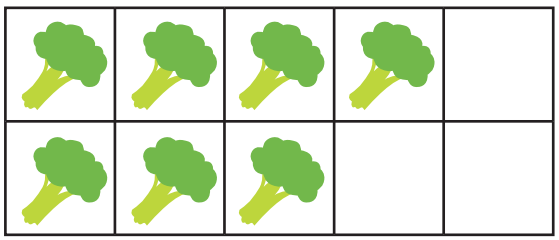

= ☐

9

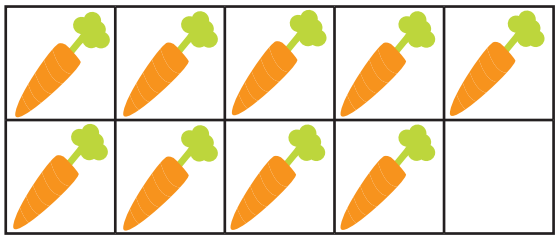

+

6

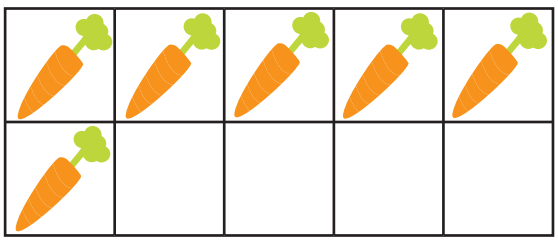

= ☐

Copyright 2008-2009 Education.com

Created by : education.com
www.education.com/worksheets

Fruity Addition

Add together the fruits that are in each box and write your answer in the box on the right.

1

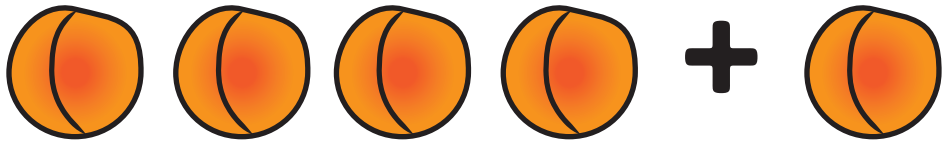

4
+1
_____

2

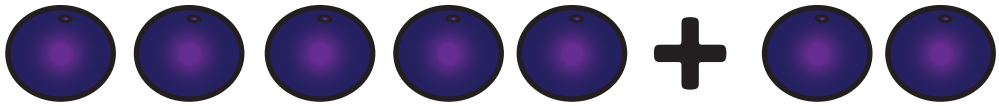

5
+2
_____

3

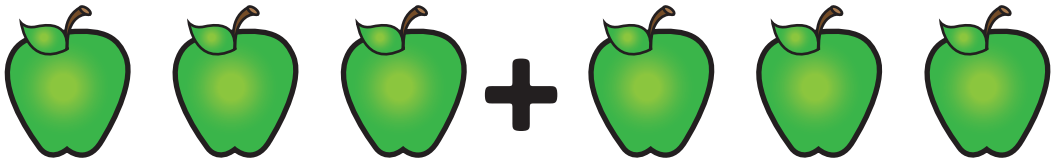

3
+3
_____

4

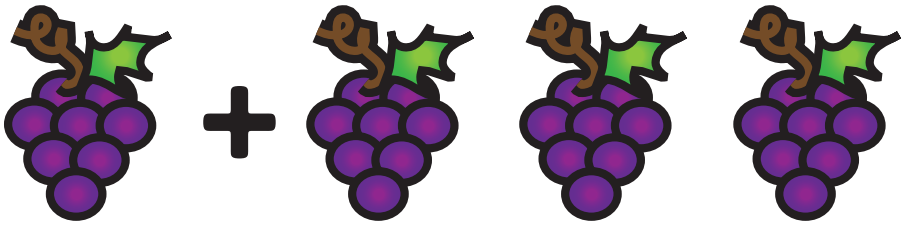

1
+3
_____

education.com Copyright © 2011-2012 by Education.com

Animals
Addition

Add together the animals that are in each box and write your answer in the box on the right.

1

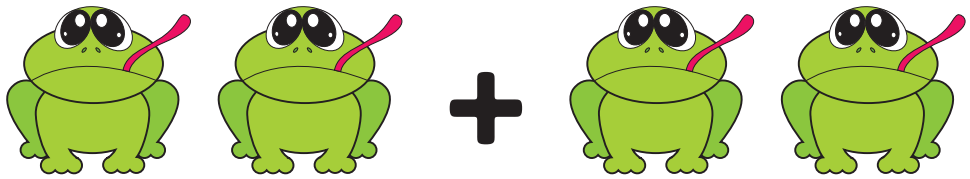

$$\begin{array}{r} 2 \\ +2 \\ \hline \end{array}$$

2

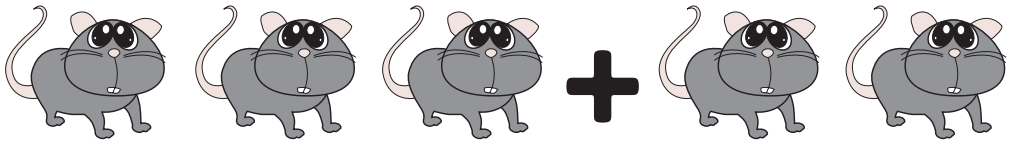

$$\begin{array}{r} 3 \\ +2 \\ \hline \end{array}$$

3

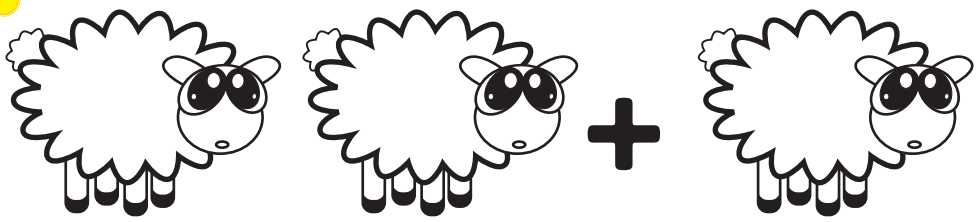

$$\begin{array}{r} 2 \\ +1 \\ \hline \end{array}$$

4

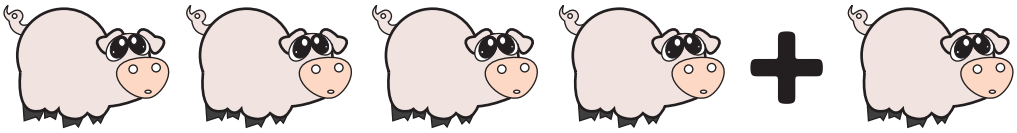

$$\begin{array}{r} 4 \\ +1 \\ \hline \end{array}$$

education.com Copyright © 2011-2012 by Education.com

easy

Garden Math

How many of each picture do you see? Add them up and write the number in the box!

4 + 4 = ☐

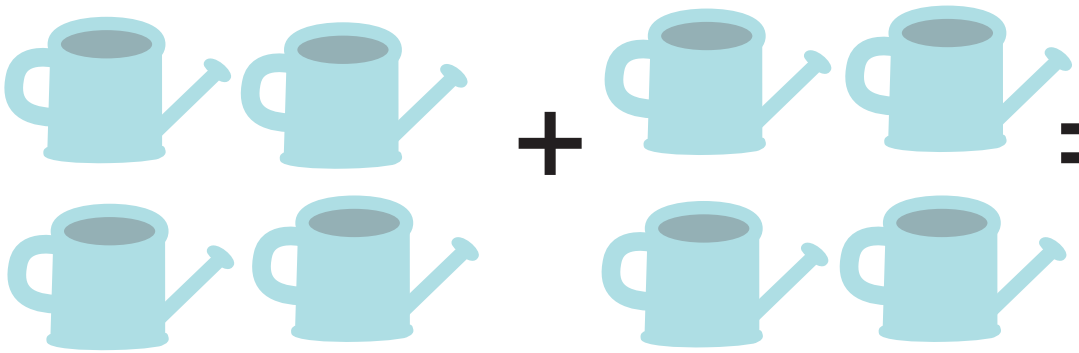

5 + 1 = ☐

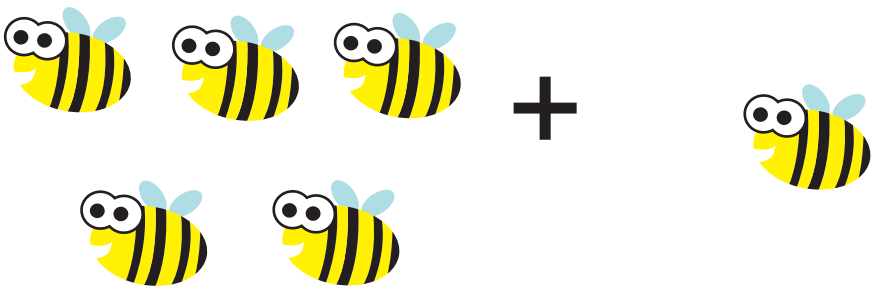

2 + 5 = ☐

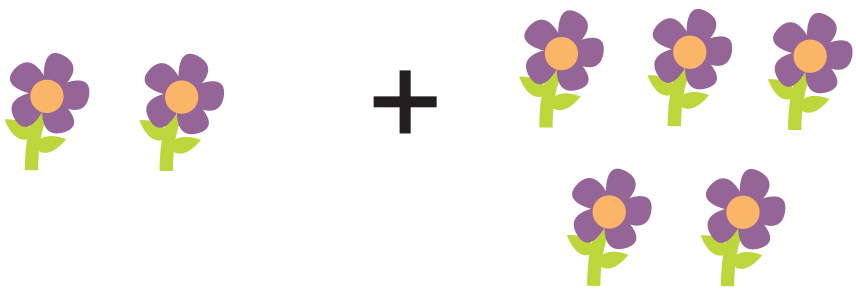

Copyright 2008-2009 Education.com

Created by : education.com
www.education.com/worksheets

It's Spring!

Addition

Add together the spring items that are in each box and write your answer in the box on the right.

1

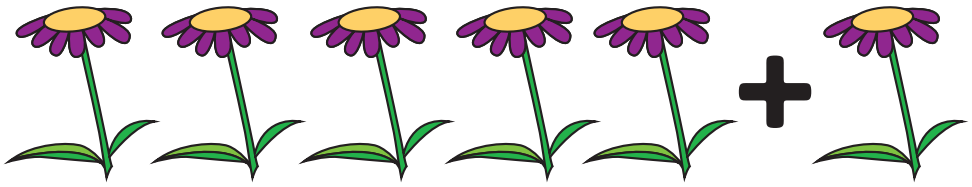

5
+1
_____

2

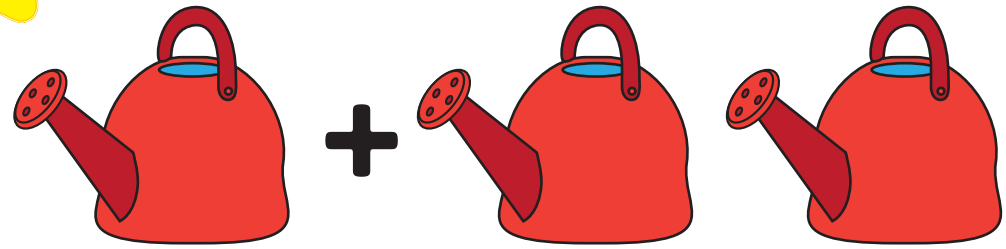

1
+2
_____

3

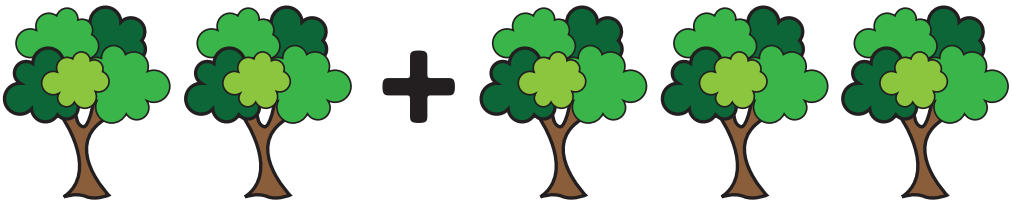

2
+3
_____

4

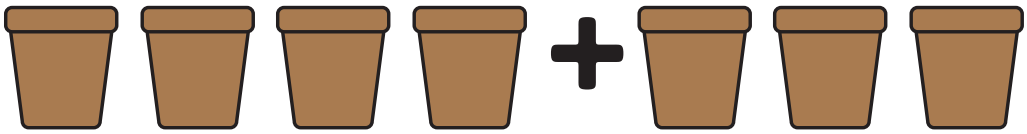

4
+3
_____

education.com Copyright © 2011-2012 by Education.com

Harvest Time

Addition

Add together the grains that are in each box and write your answer in the box on the right.

1

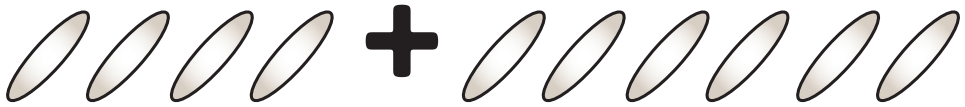

4
+6
_____

2

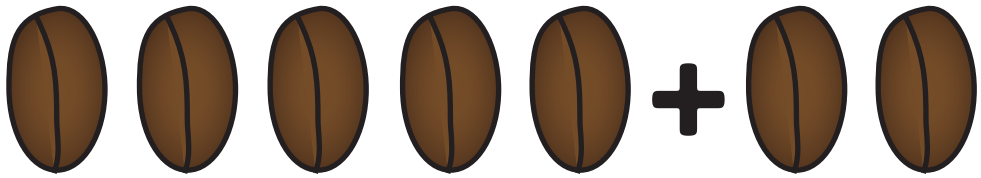

5
+2
_____

3

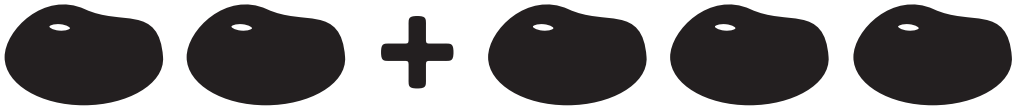

2
+3
_____

4

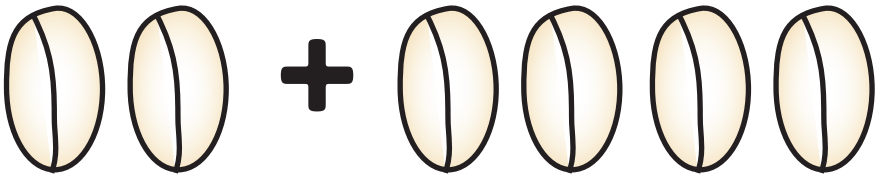

2
+4
_____

education.com Copyright © 2011-2012 by Education.com

medium

Space Math

How many of each picture do you see? Add them up and write the number in the box!

9

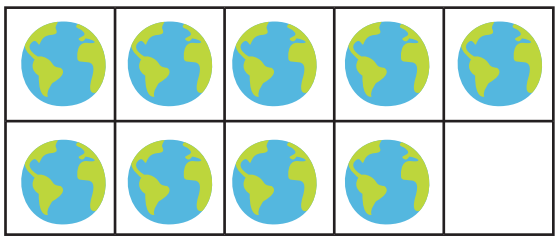

+

7

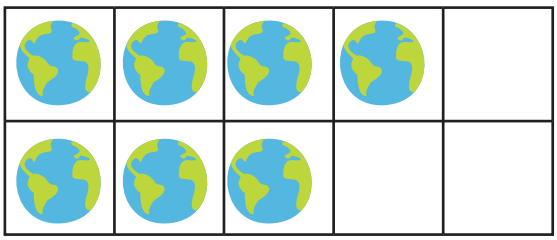

= ☐

10

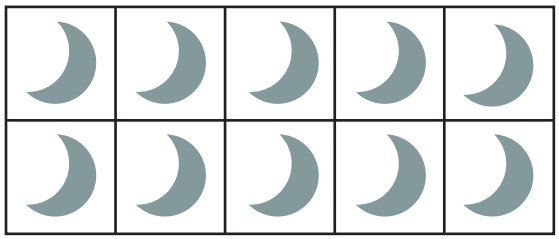

+

5

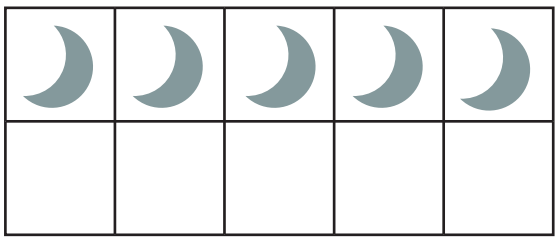

= ☐

7

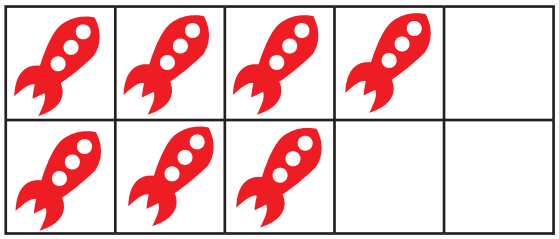

+

8

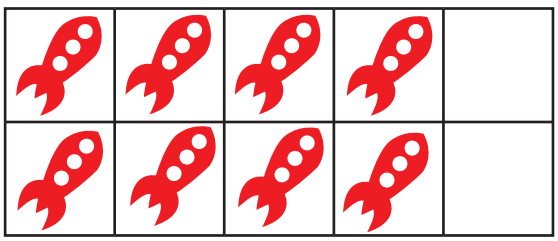

= ☐

Copyright 2008-2009 Education.com

Created by : education.com
www.education.com/worksheets

Blossoms
Addition

Add together the flowers that are in each box and write your answer in the box on the right.

1

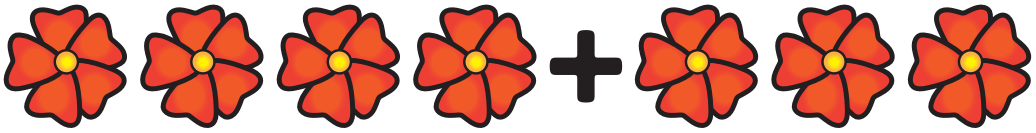

4
+3
_____

2

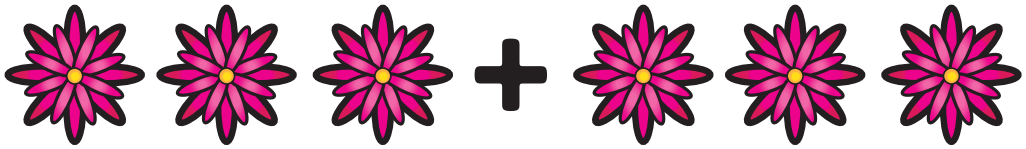

3
+3
_____

3

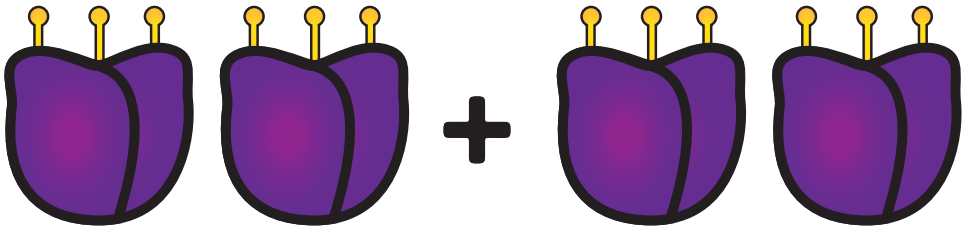

2
+2
_____

4

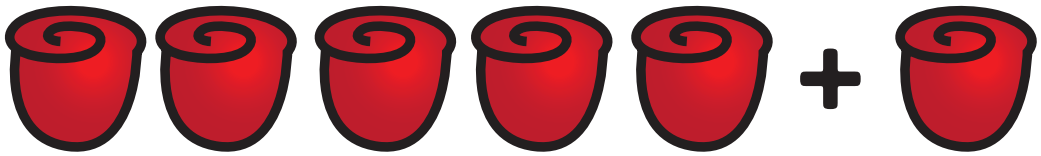

5
+1
_____

education.com Copyright © 2011-2012 by Education.com

Twinkle, Twinkle

Addition

Add together the stars that are in each box and write your answer in the box on the right.

1

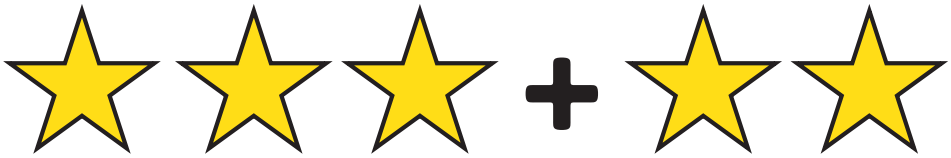

$$\begin{array}{r} 3 \\ +2 \\ \hline \end{array}$$

2

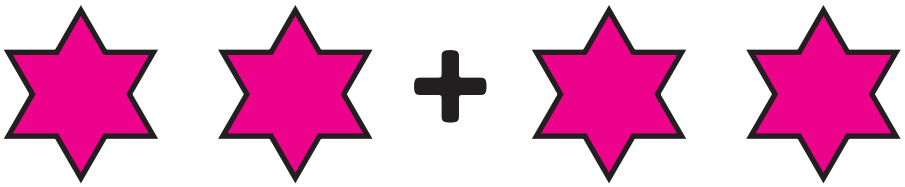

$$\begin{array}{r} 2 \\ +2 \\ \hline \end{array}$$

3

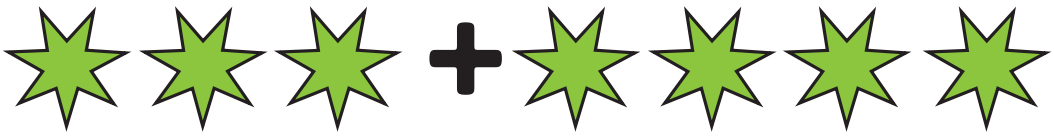

$$\begin{array}{r} 3 \\ +4 \\ \hline \end{array}$$

4

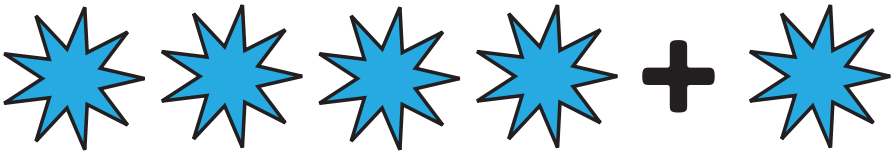

$$\begin{array}{r} 4 \\ +1 \\ \hline \end{array}$$

education.com Copyright © 2011-2012 by Education.com

More worksheets at www.education.com/worksheets

Kindergarten

Counting

Ducky In The Pond

These ponds are missing ducks. Cut out each duck below and paste them into the pond to match the number written.

3

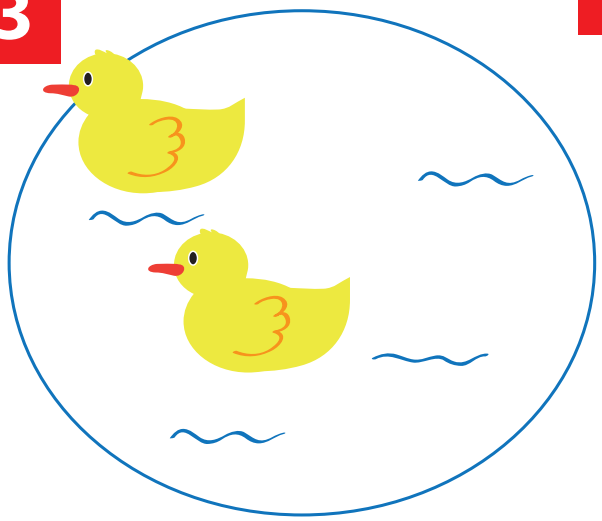

5

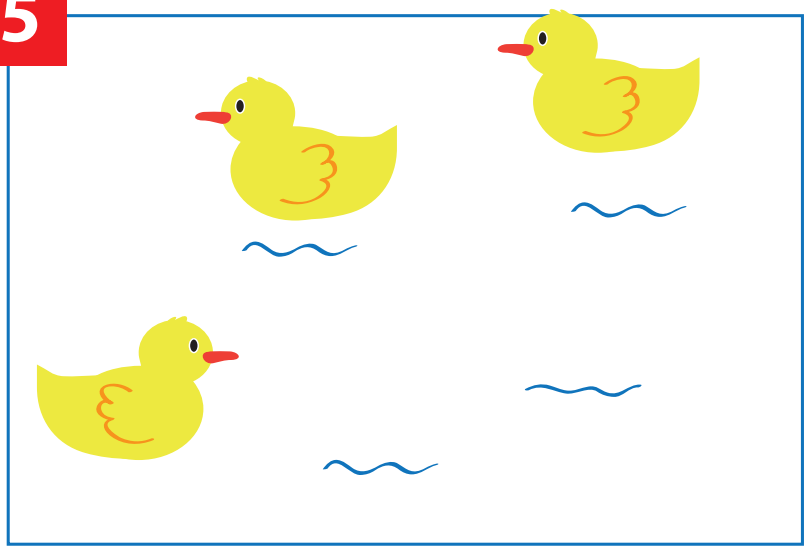

8

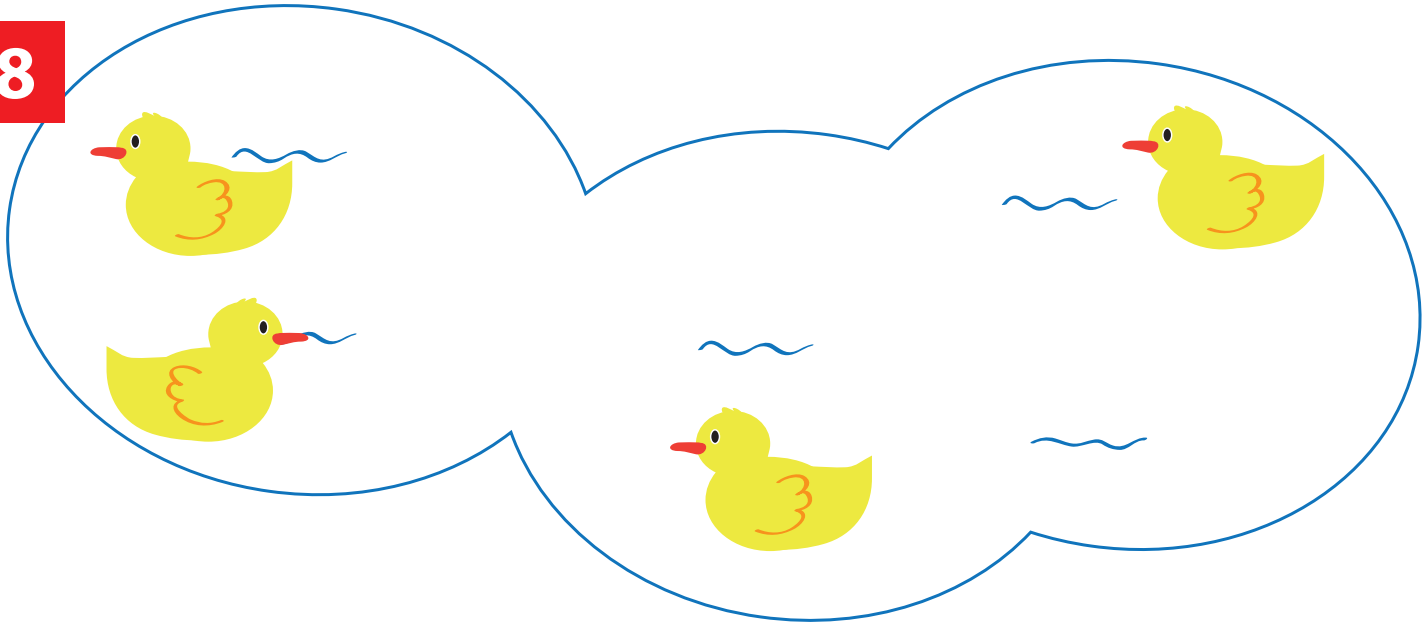

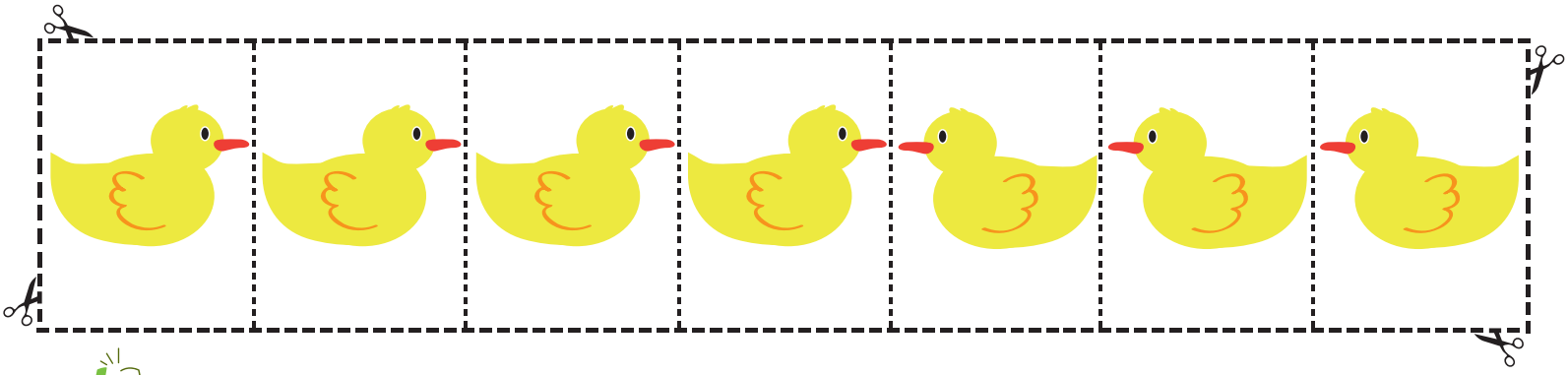

education.com Copyright © 2010-2011 by Education.com

It's Summer!

Addition

Add together the summer items that are in each box and write your answer in the box on the right.

1

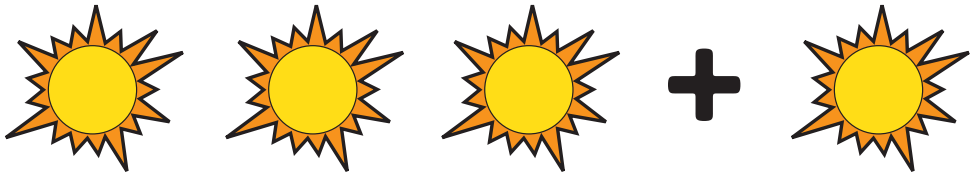

$$\begin{array}{r} 3 \\ +1 \\ \hline \end{array}$$

2

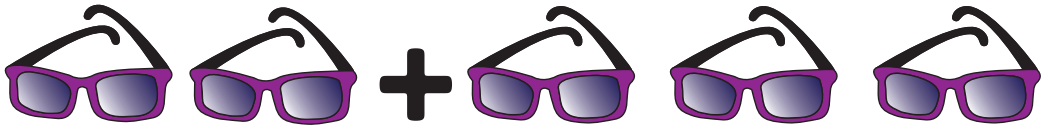

$$\begin{array}{r} 2 \\ +3 \\ \hline \end{array}$$

3

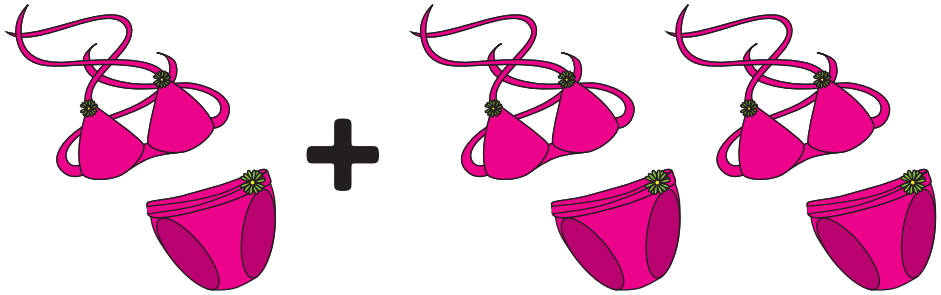

$$\begin{array}{r} 1 \\ +2 \\ \hline \end{array}$$

4

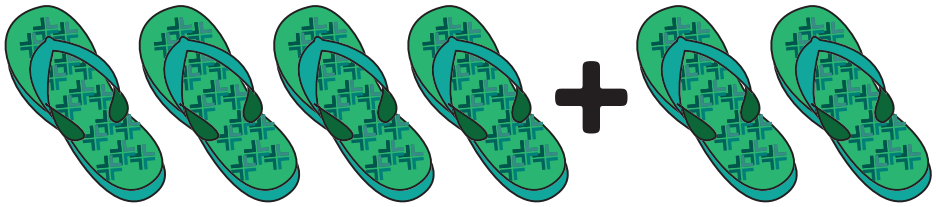

$$\begin{array}{r} 4 \\ +2 \\ \hline \end{array}$$

education.com Copyright © 2011-2012 by Education.com

Veggies
Addition

Add together the vegetables that are in each box and write your answer in the box on the right.

1

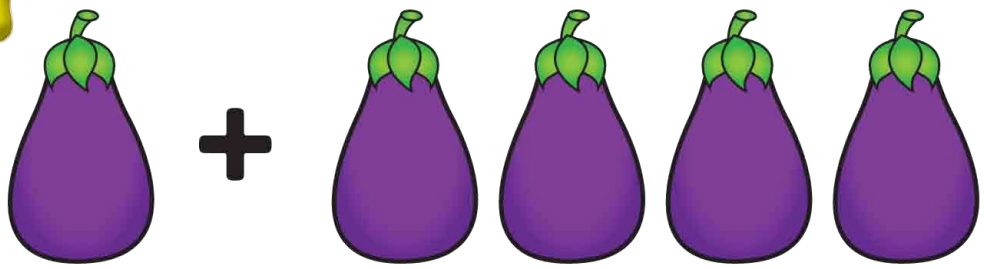

$$\begin{array}{r} 1 \\ +4 \\ \hline \end{array}$$

2

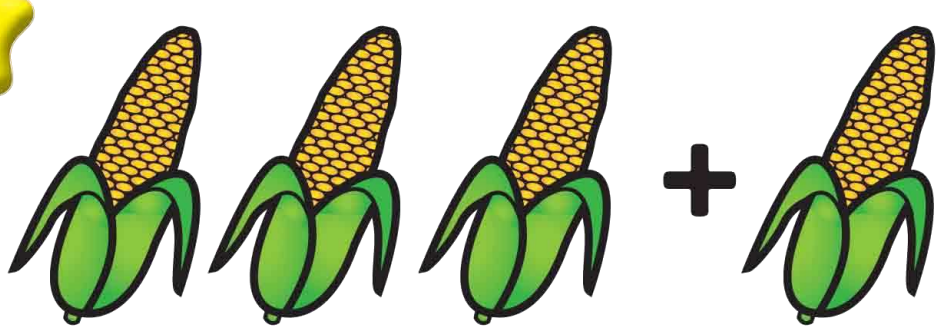

$$\begin{array}{r} 3 \\ +1 \\ \hline \end{array}$$

3

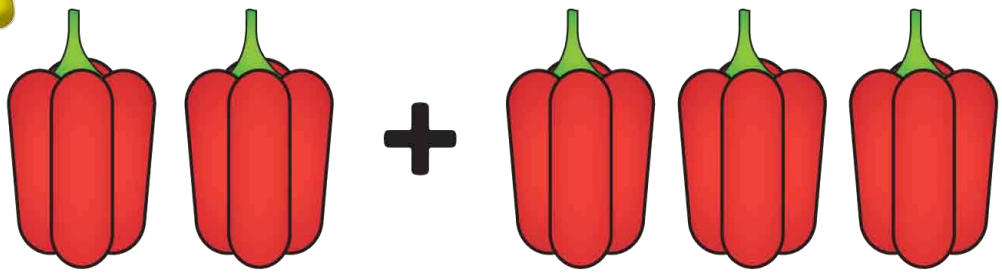

$$\begin{array}{r} 2 \\ +3 \\ \hline \end{array}$$

4

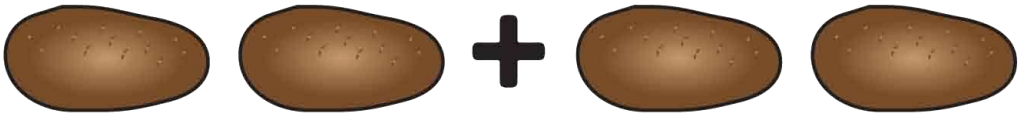

$$\begin{array}{r} 2 \\ +2 \\ \hline \end{array}$$

education.com Copyright © 2011-2012 by Education.com

medium

Fruit Math

How many of each picture do you see? Add them up and write the number in the box!

10

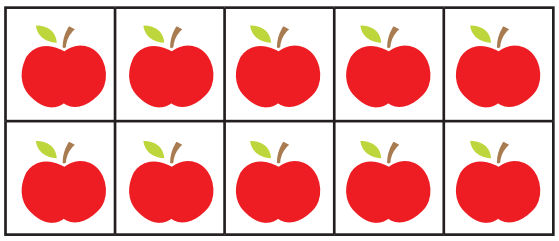

+

2

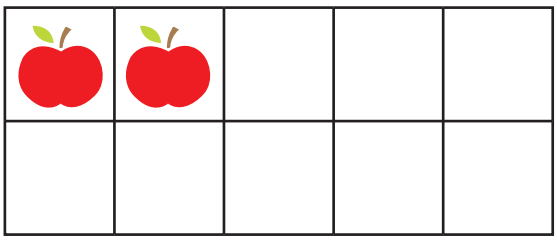

= ☐

8

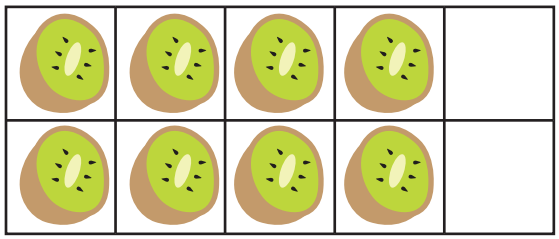

+

3

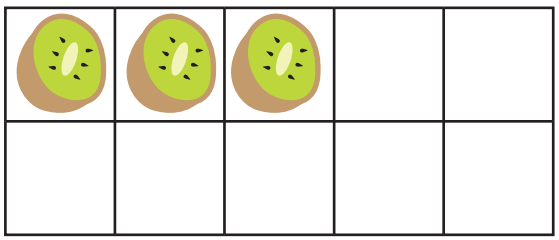

= ☐

6

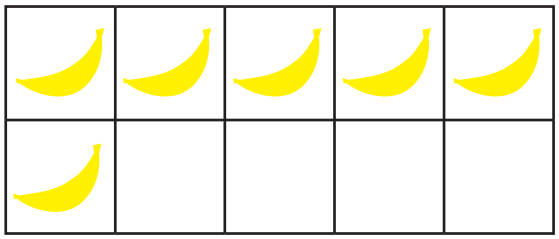

+

7

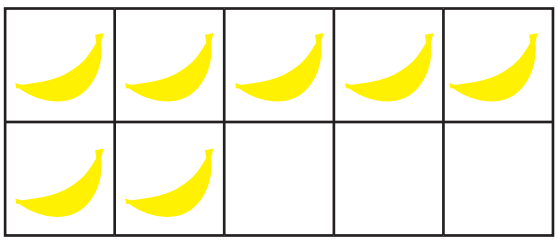

= ☐

Copyright 2008-2009 Education.com

Created by : education.com
www.education.com/worksheets

Kindergarten

Counting

Flowers In the Garden

These gardens are missing flowers! Cut out each flower below and paste them into the garden to match the number written.

2

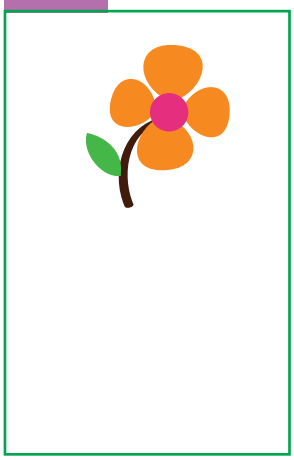

4

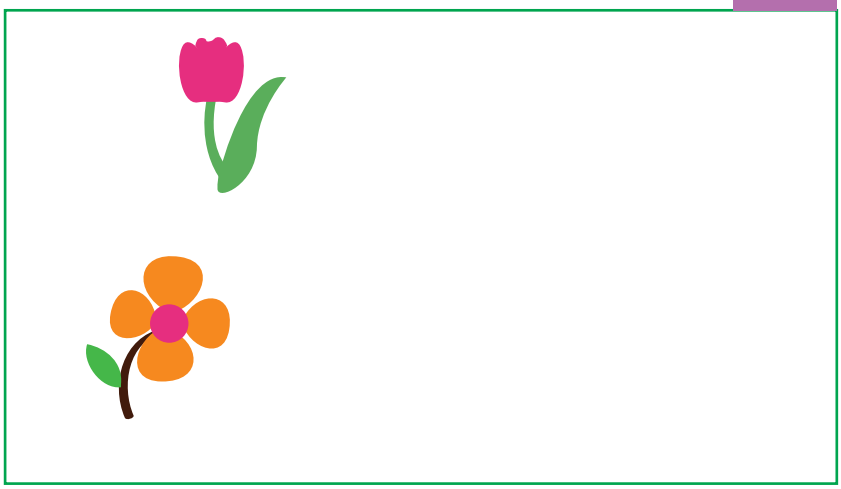

6

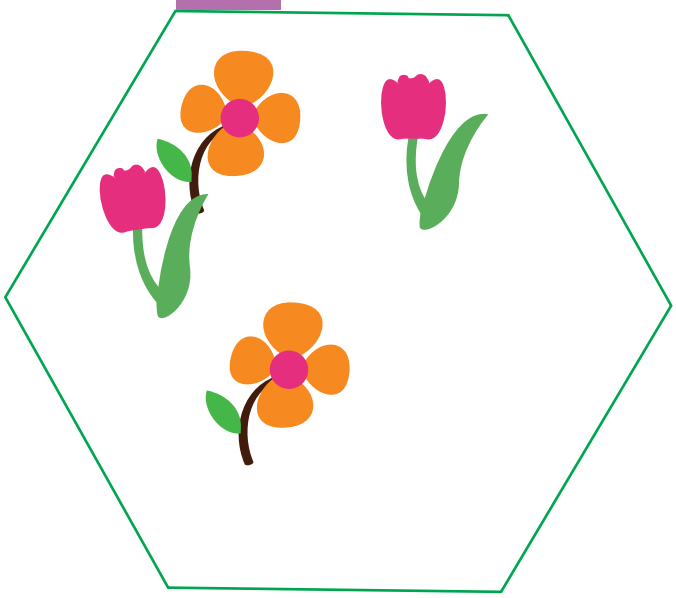

9

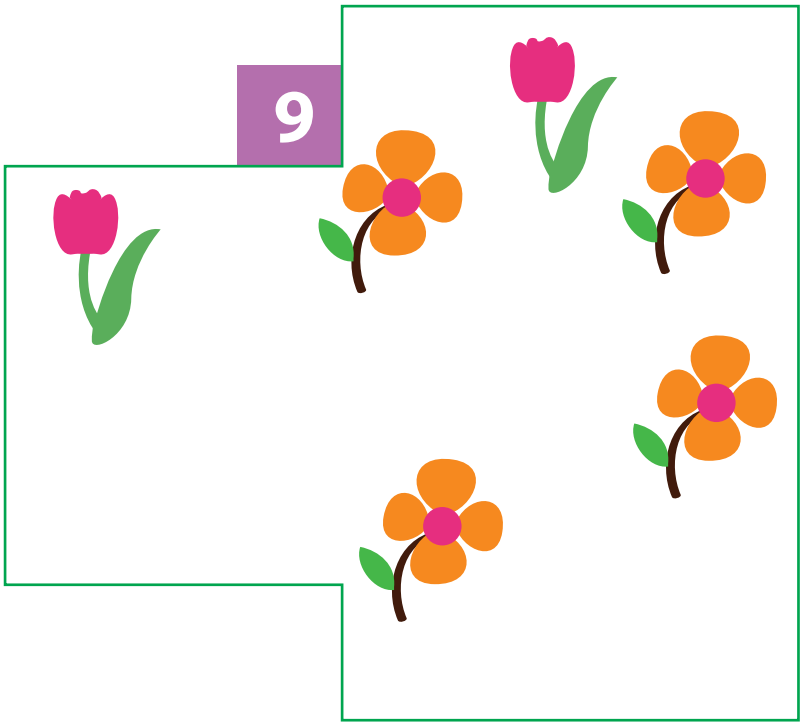

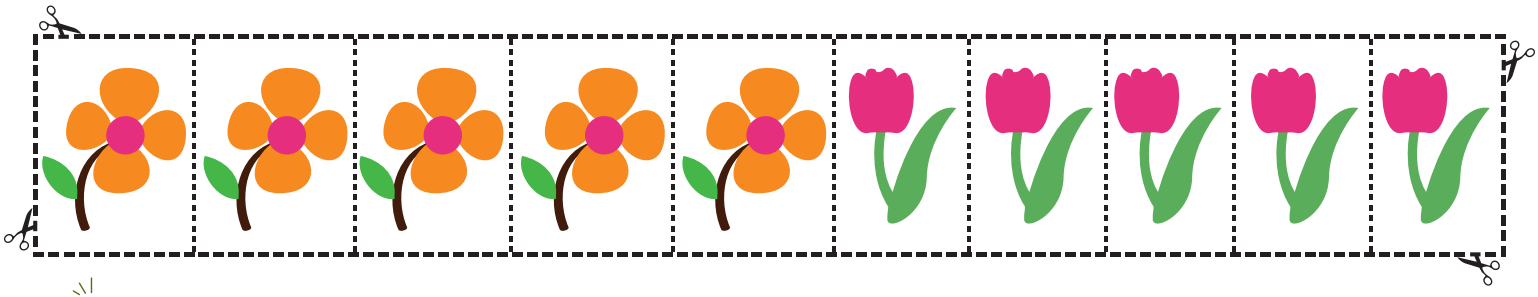

education.com Copyright © 2010-2011 by Education.com

Great job!

_____

is an Education.com math superstar

education.com